Name _____

Graduated Cylinders

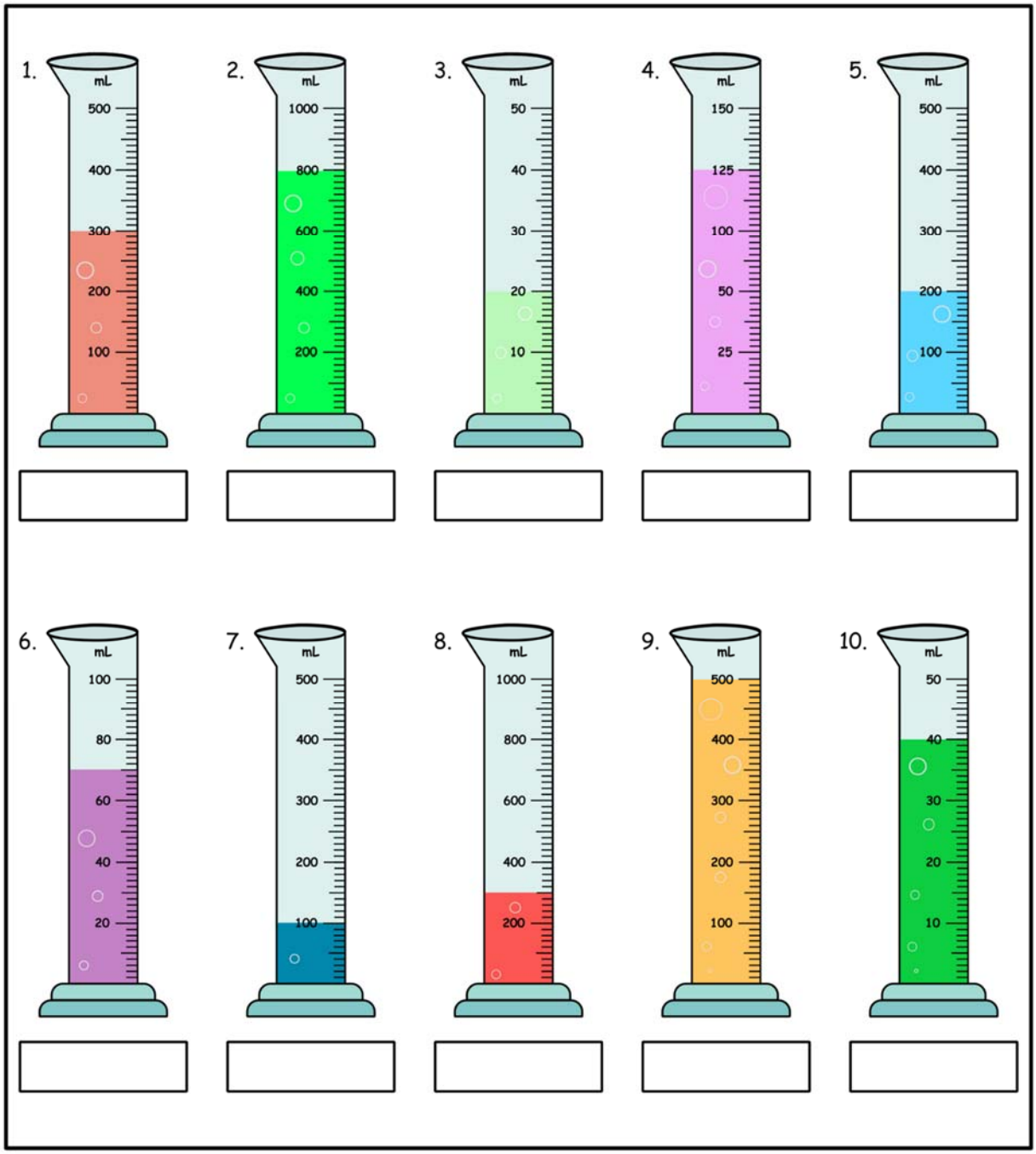

Read each graduated cylinder and write the amount in mL.

© 15Worksheets.com