Name _____

# Comparing temperatures

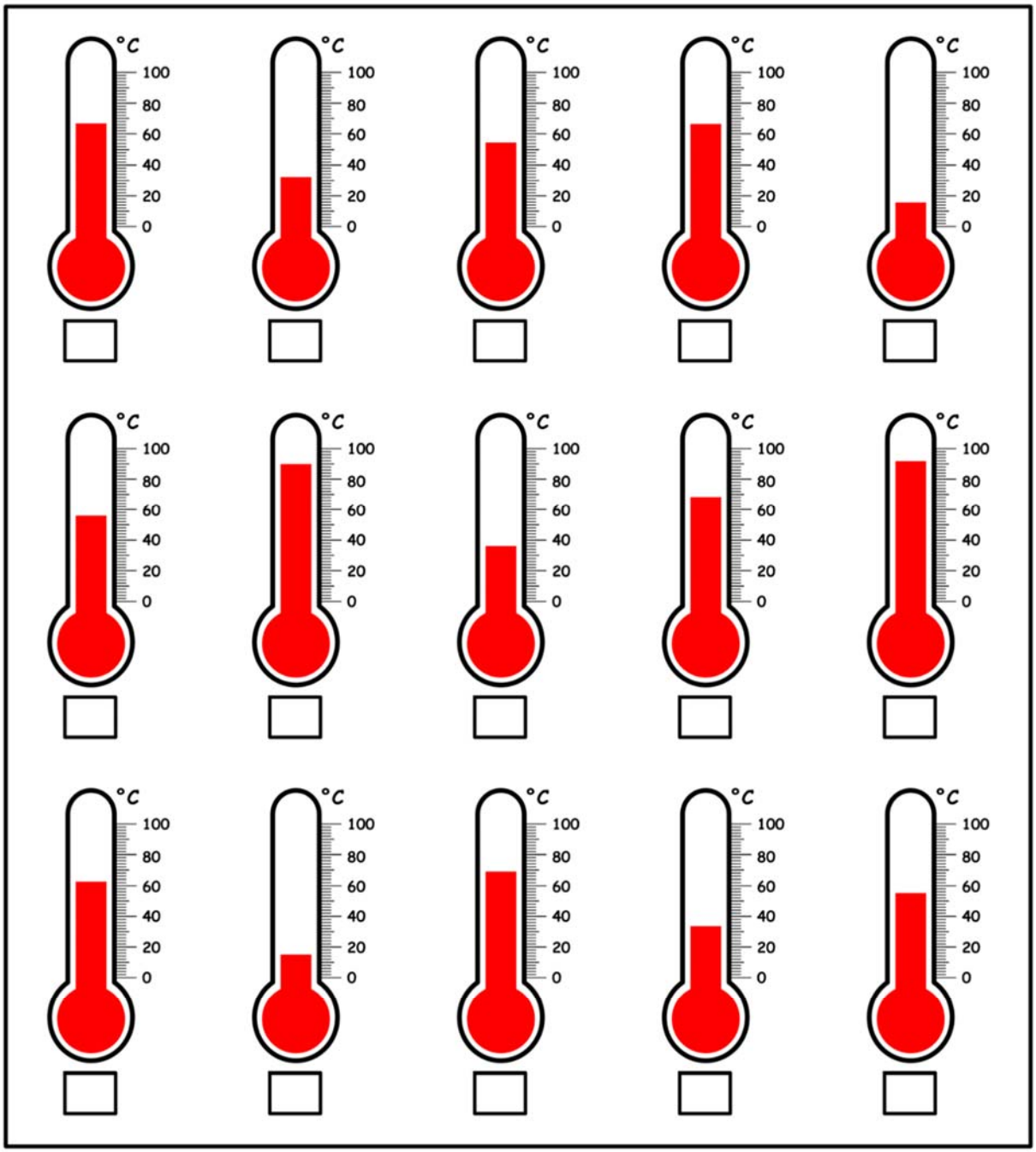

Look each thermometer and check the one that is 50°C or more.

© 15Worksheets.com