Name _____

Reading a Weighted Balance and Scale

Draw the pointer on each of the following weighing scales.

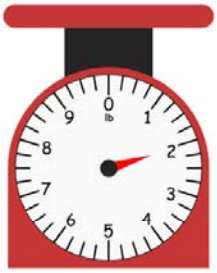 5 lb	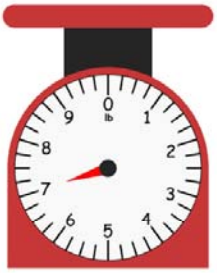 7 lb	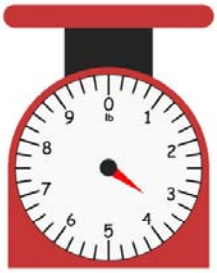 3.5 lb
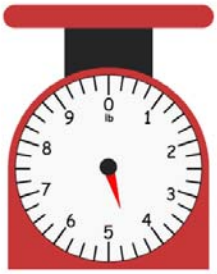 4.5 lb	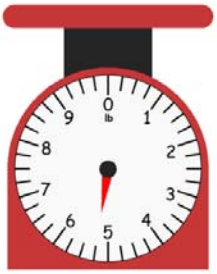 5.25 lb	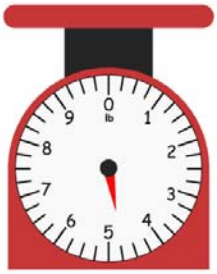 4.75 lb
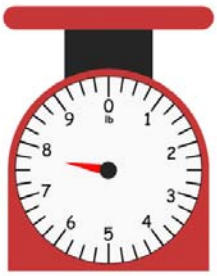 7.75 lb	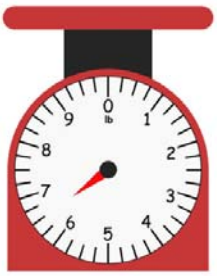 6.5 lb	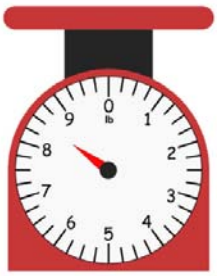 8.5 lb

© 15Worksheets.com