Name _____

Forms of Energy

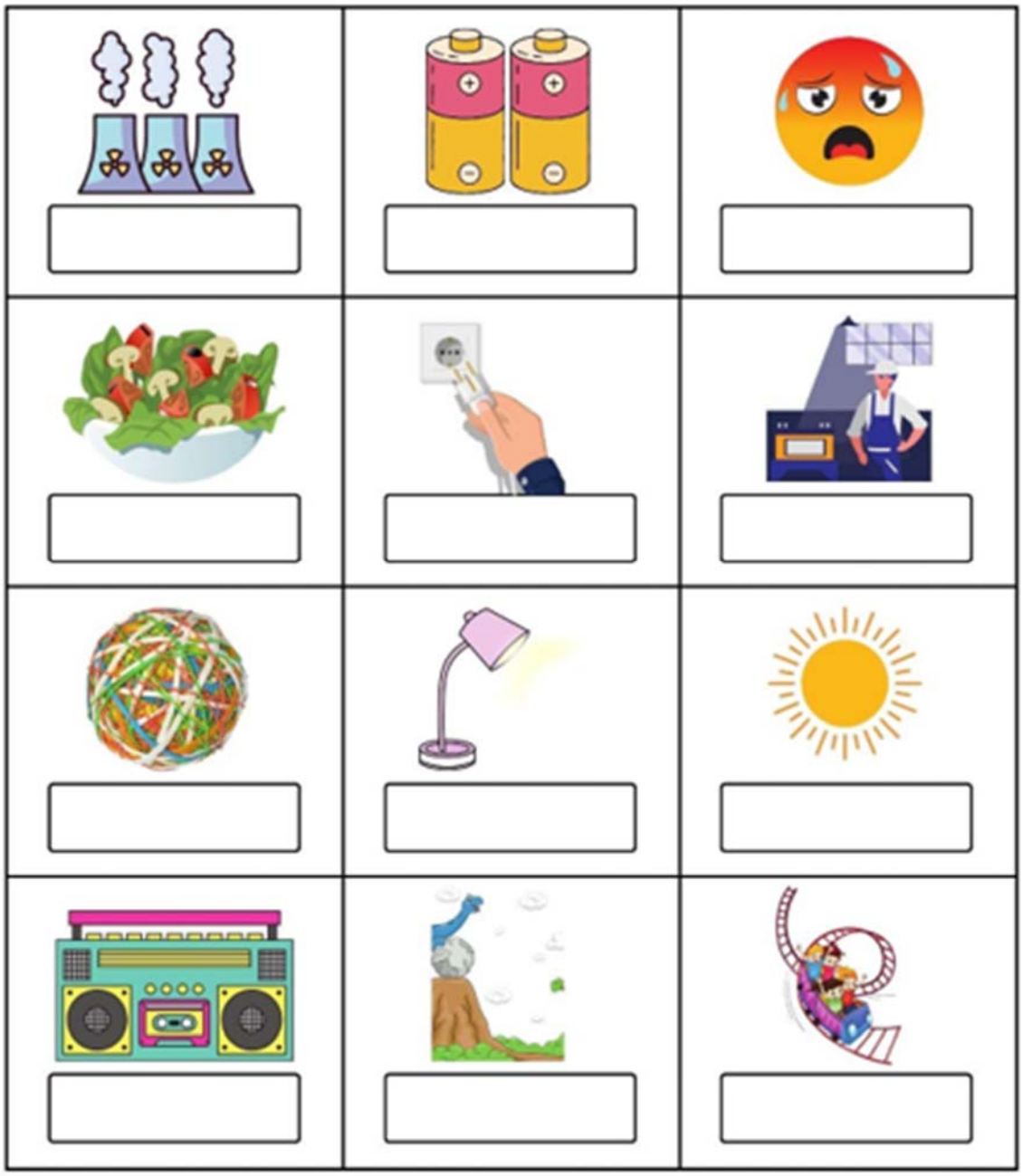

Look at the pictures and write the words in the correct place

Kinetic	Mechanical	Radiant	Stored
Potential	Light	Chemical	Nuclear
Sound	Elastic	Electrical	Heat

© 15Worksheets.com