Name _____

Graduated Cylinders

Calculate the total reading of graduated cylinder in each set.

1)

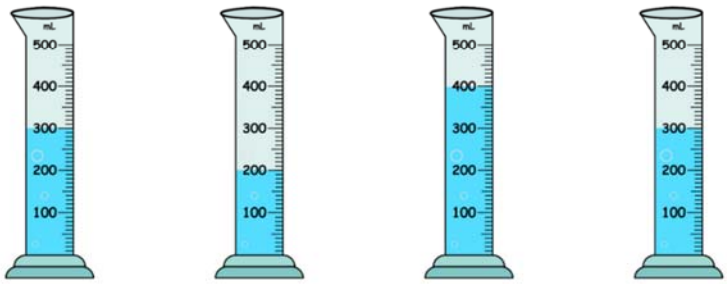

1200 mL

2)

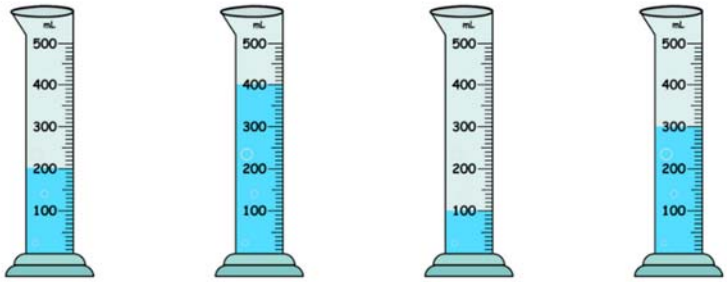

1000 mL

3)

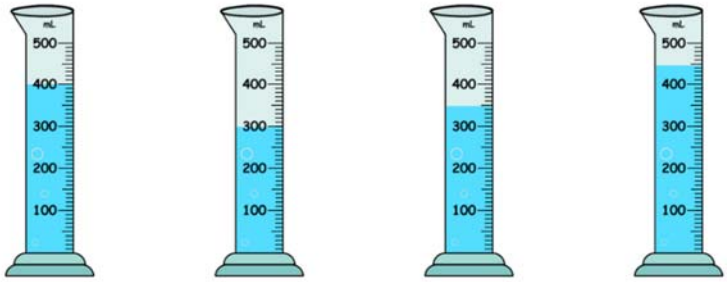

1500 mL

4)

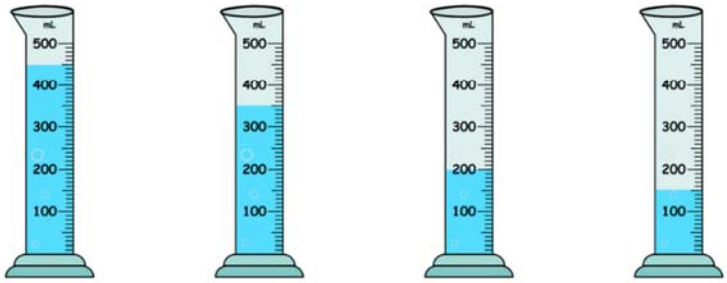

1150 mL

© 15Worksheets.com