Name _____

Graduated Cylinders

Calculate the total reading of graduated cylinder in each set.

1)

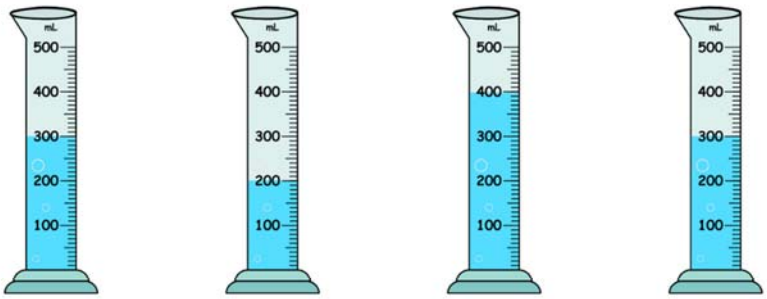

2)

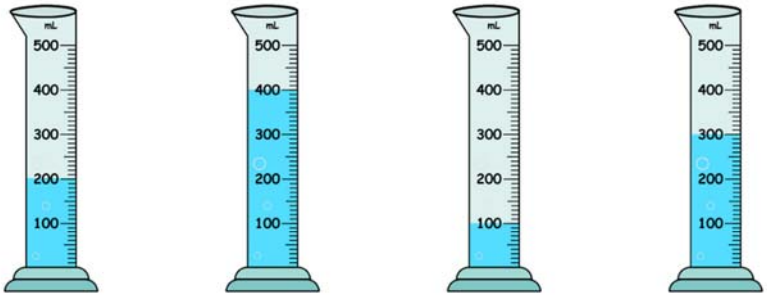

3)

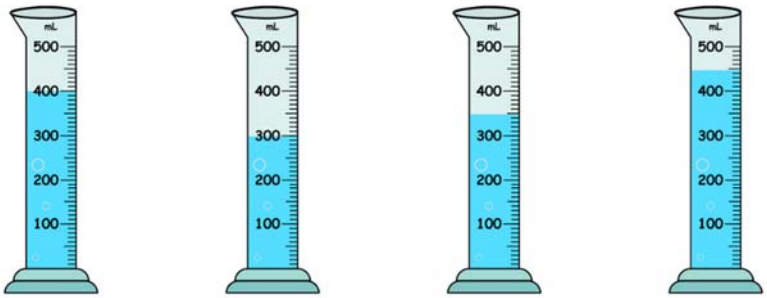

4)

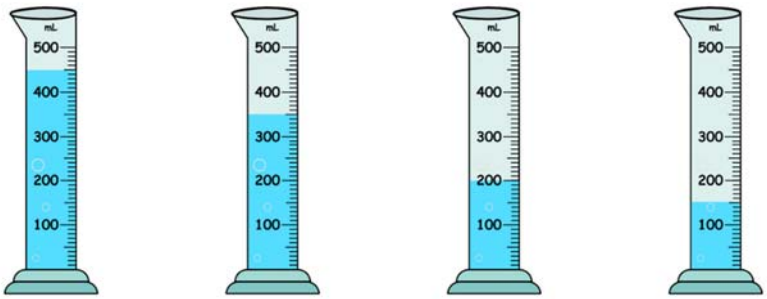

© 15Worksheets.com