Name _____

Graduated Cylinders

Shade each graduated cylinder to the leveel indicated below.

1. 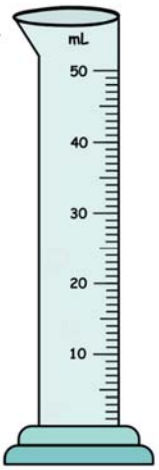

40 mL

2. 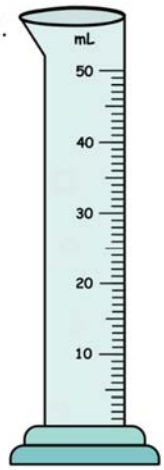

20 mL

3. 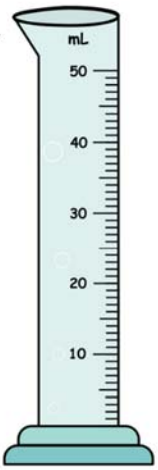

35 mL

4. 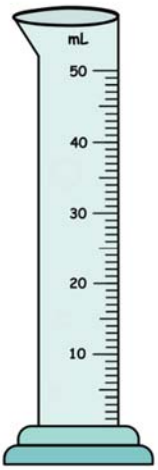

10 mL

5. 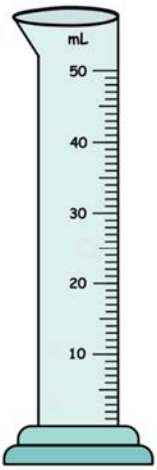

40 mL

6. 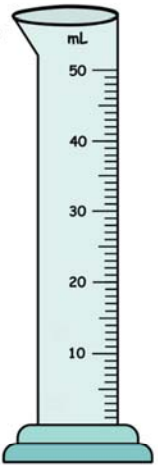

45 mL

7. 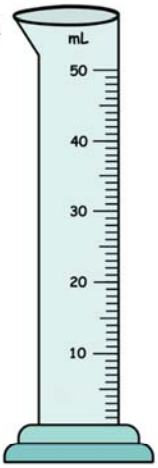

35 mL

8. 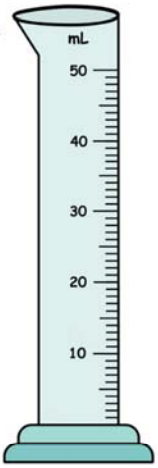

15 mL

9. 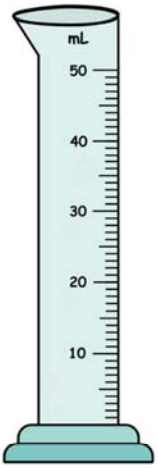

25 mL

10. 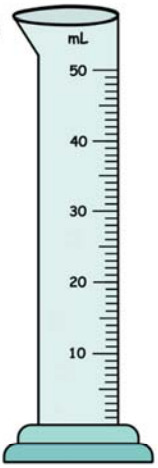

45 mL

© 15Worksheets.com