Name _____

Liquid Measurement

Shade each jug to the level indicated below.

1) 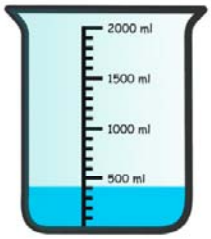

400 mL

2) 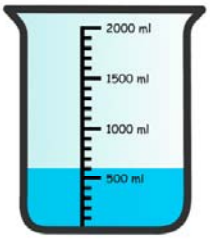

600 mL

3) 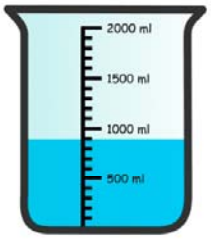

900 mL

4) 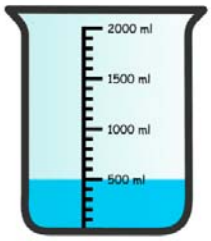

500 mL

5) 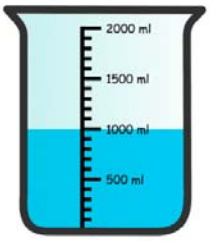

1200 mL

6) 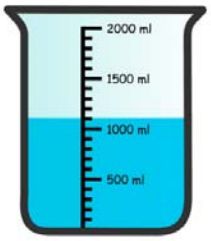

1100 mL

7) 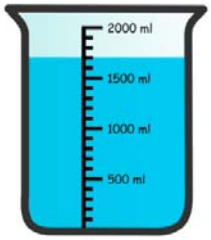

1700 mL

8) 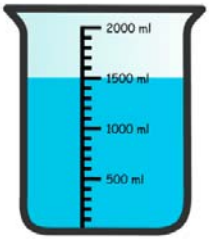

1500 mL

9) 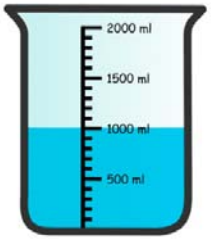

1000 mL

© 15Worksheets.com