Name _____

Liquid Measurement

Write the volume of water in each container.

1) 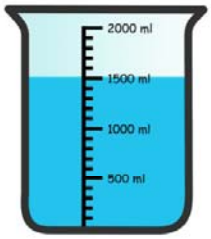

1500 ml

2) 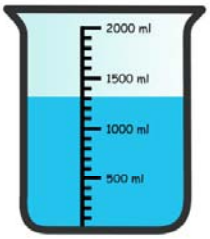

1300 ml

3) 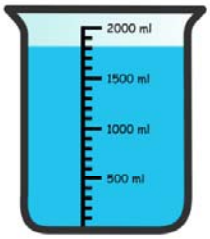

1800 ml

4) 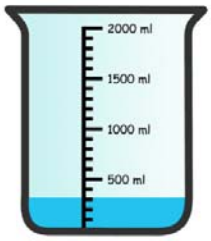

300 ml

5) 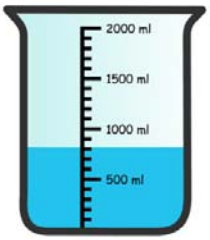

800 ml

6) 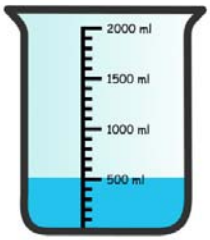

500 ml

7) 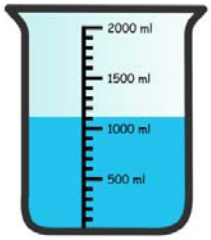

1100 ml

8) 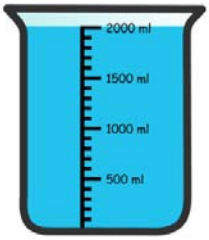

2000 ml

9) 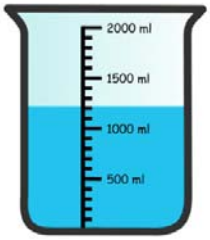

1200 ml

© 15Worksheets.com