Name _____

Graduated Cylinders

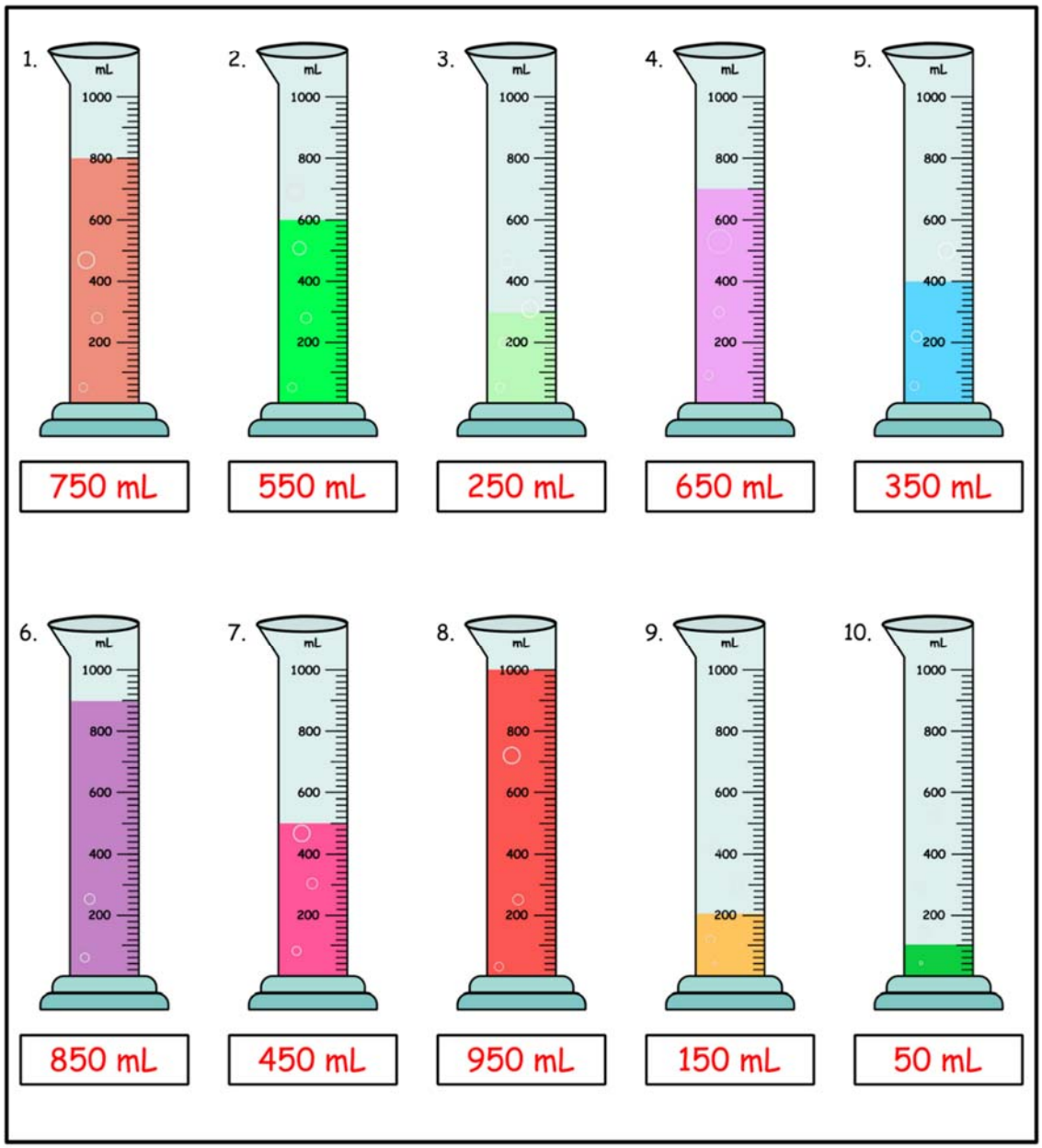

If we remove 50 mL of liquid in each graduated cylinder
what will be the new reading?

© 15Worksheets.com