Name _____

Measures of Volume

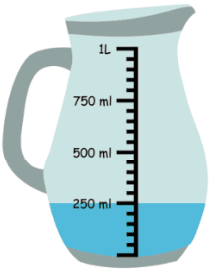

Write the volume of liquid in each jug and capacity of each jug.

Volume = _____

Capacity = _____

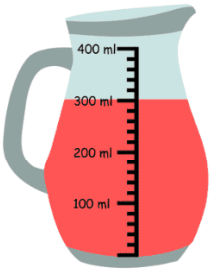

Volume = _____

Capacity = _____

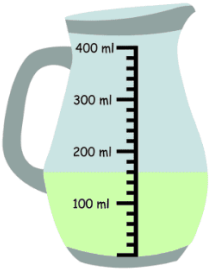

Volume = _____

Capacity = _____

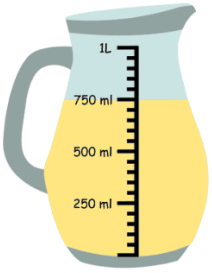

Volume = _____

Capacity = _____

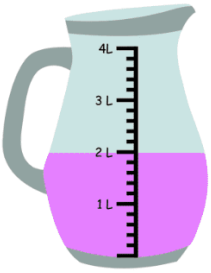

Volume = _____

Capacity = _____

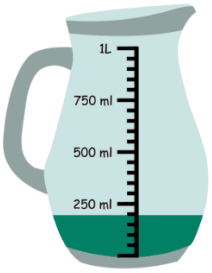

Volume = _____

Capacity = _____

© 15Worksheets.com