Name _____

Division using Models

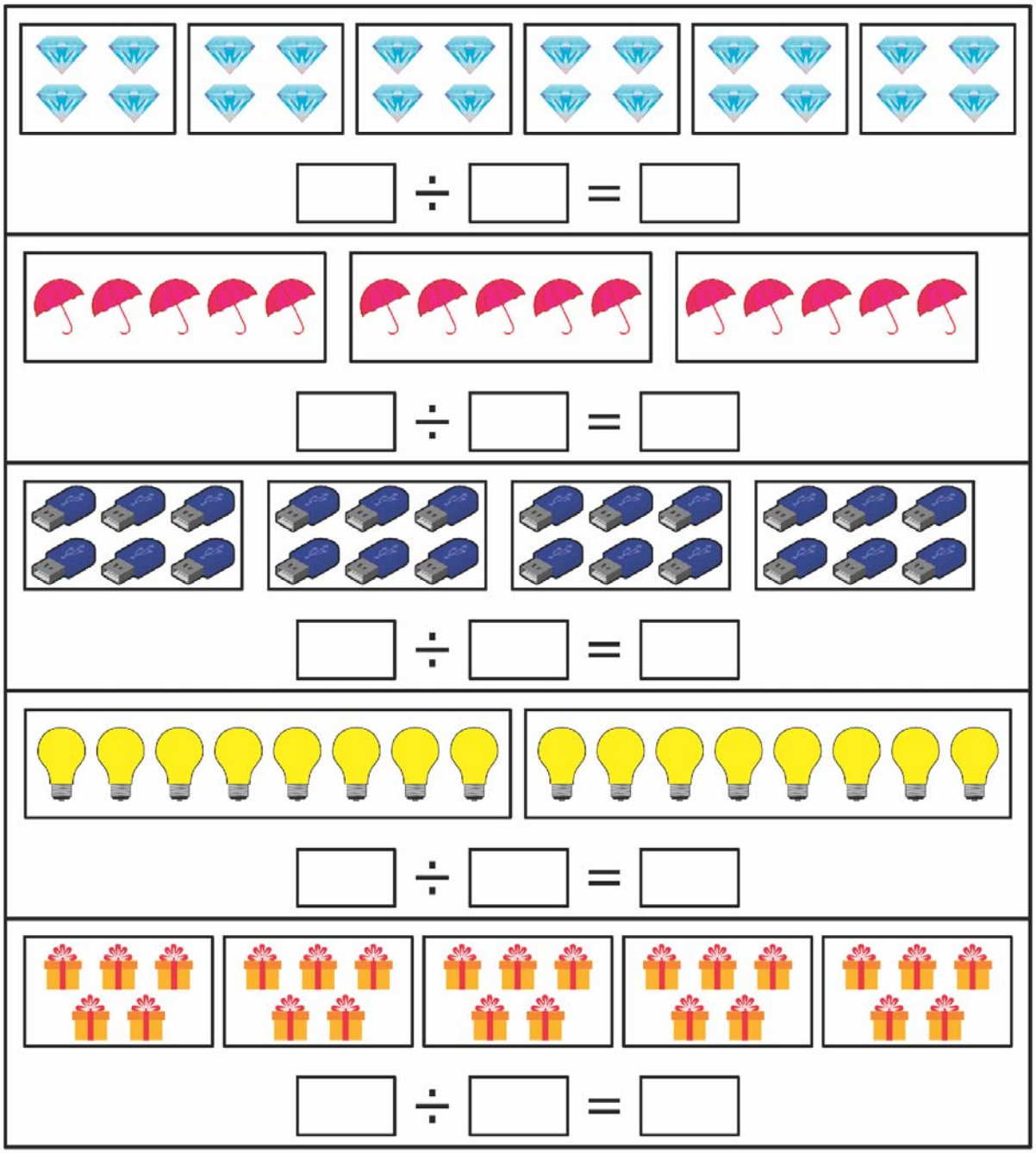

Write the division sentence for each model.

© 15Worksheets.com