Name _____

DOMINO SUBTRACTION

See the answer and make the dot to subtract.

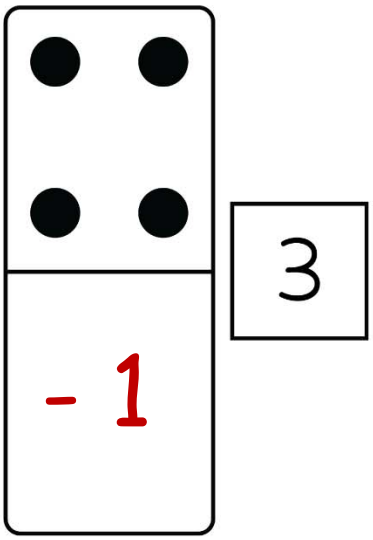

3

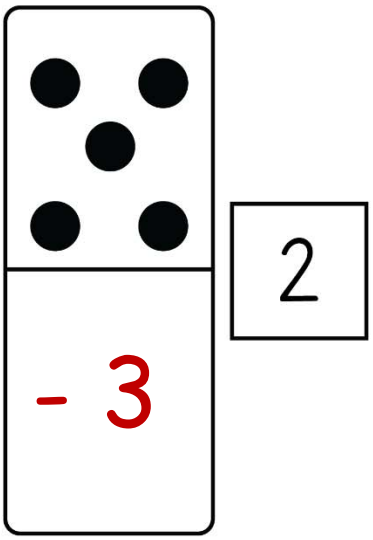

2

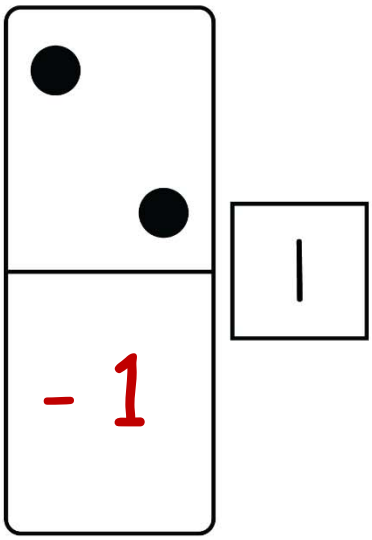

1

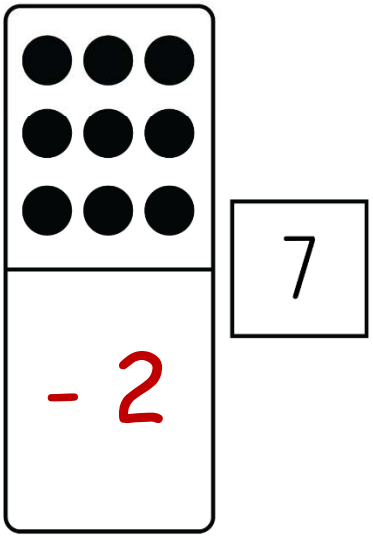

7

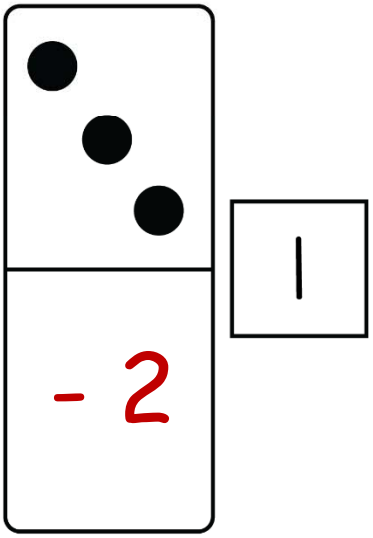

1

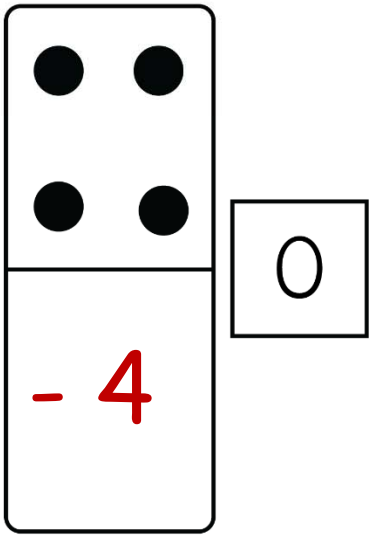

0

© 15Worksheets.com