Name _____

# DOMINO SUBTRACTION

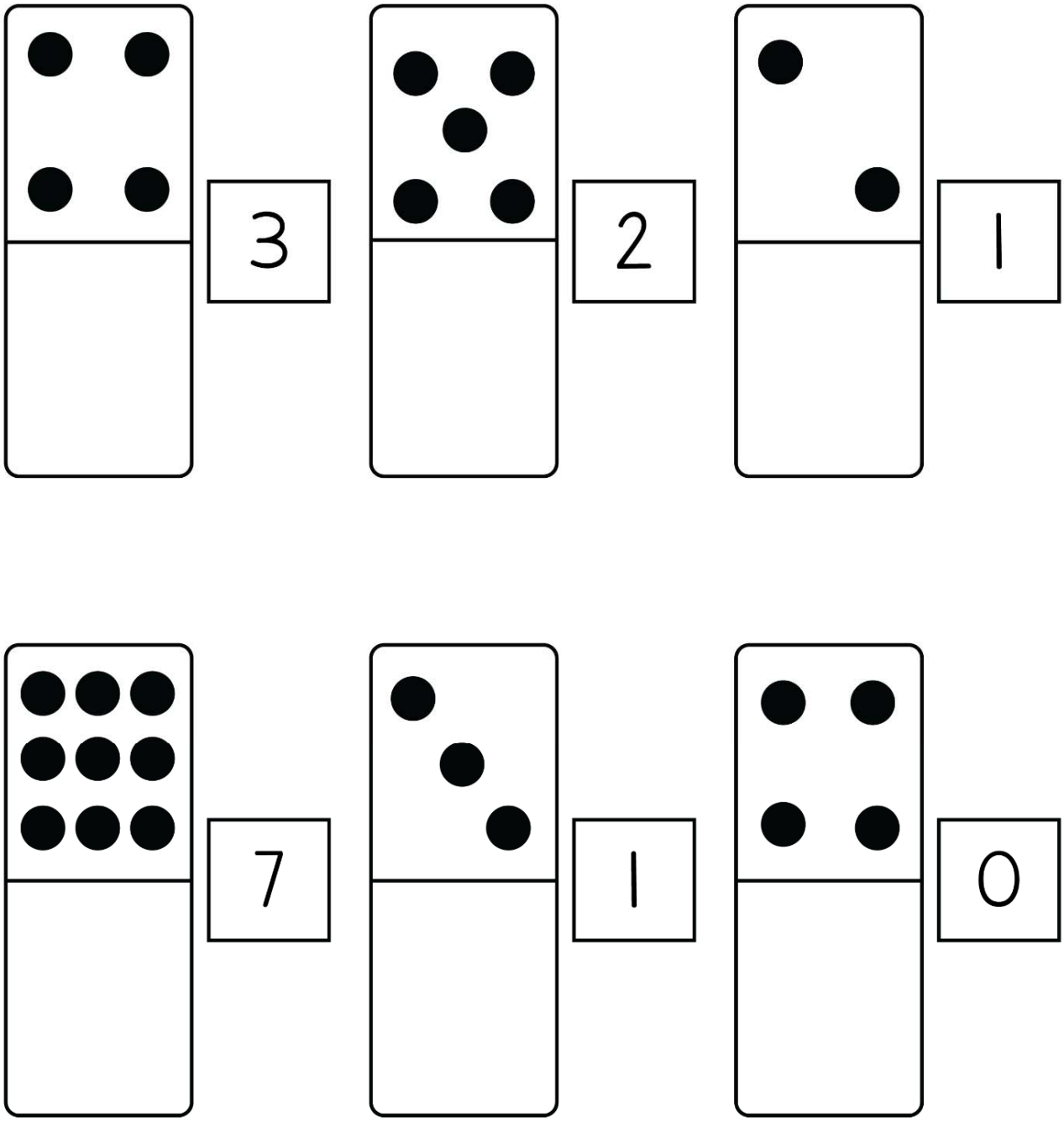

See the answer and make the dot to subtract.

© 15Worksheets.com