Name _____

Division using Models

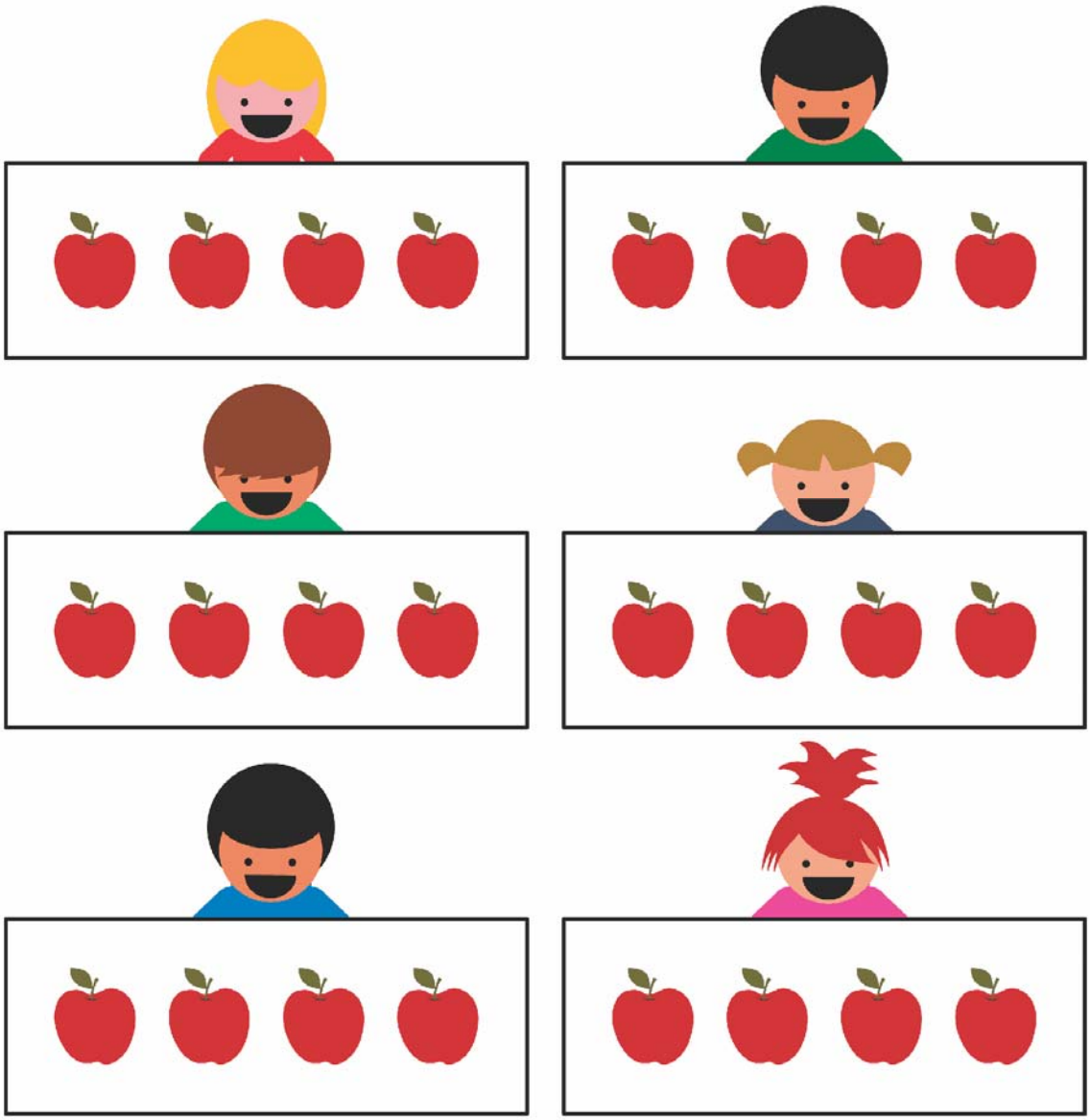

Divide 24 apples equally among 6 kids by drawing equal number of apples in each box.

How many apples each kid will get? 4

© 15Worksheets.com