Name _____

SUBTRACT WITHIN 10

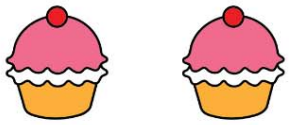

Count the objects, subtract and write the correct answer.

2 - 1

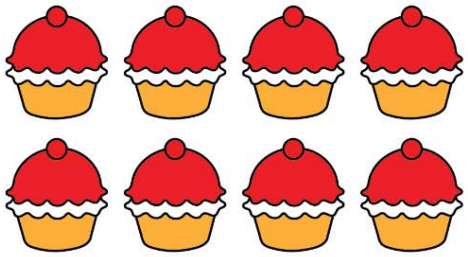

8 - 5

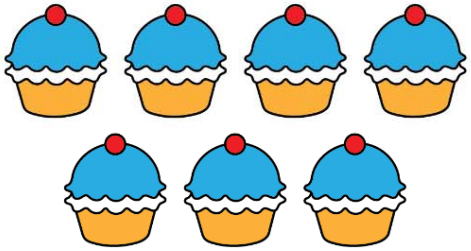

7 - 2

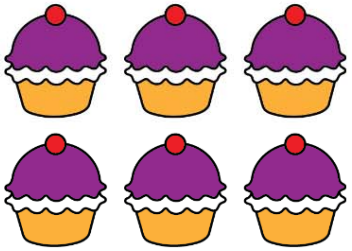

6 - 0

© 15Worksheets.com