NAME: _____

SUBTRACTION WHEELS

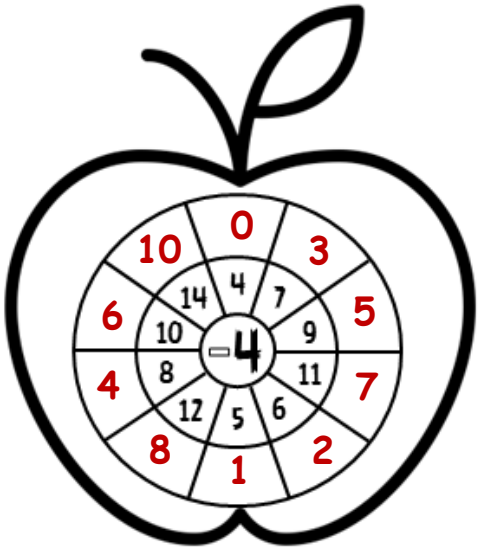

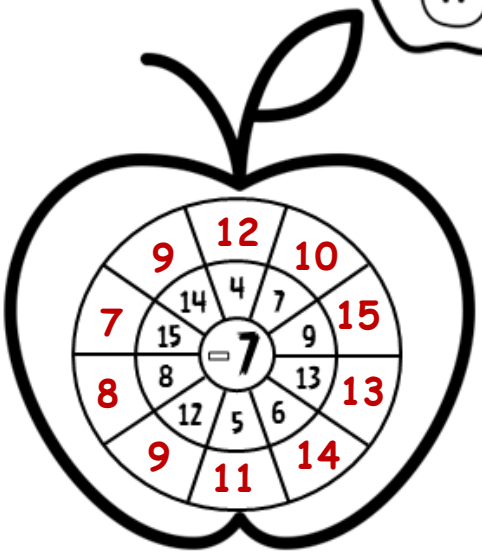

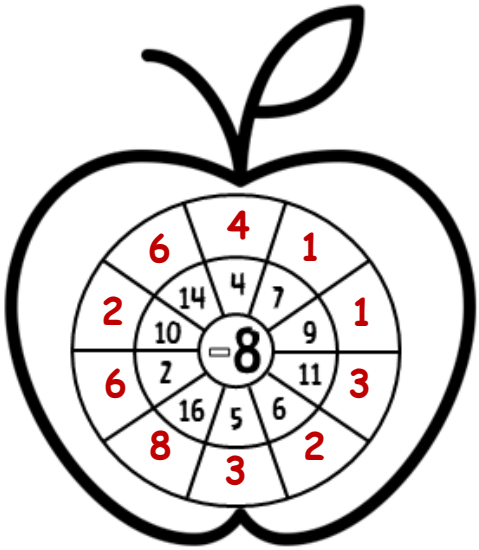

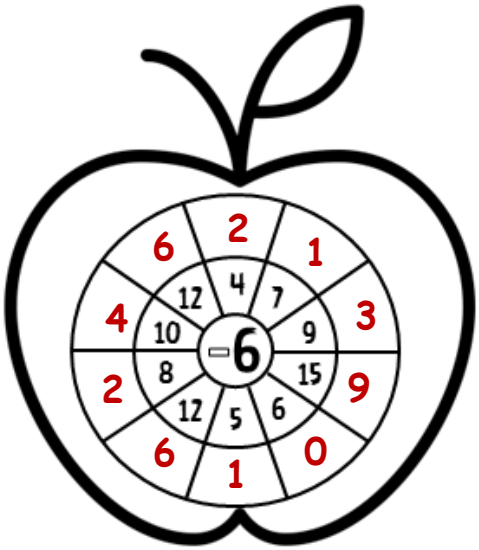

Complete the subtraction wheels. Subtract the smaller number from the larger number.

HOW DID YOU DO?

© 15Worksheets.com