NAME: _____

ONES, TENS, HUNDREDS

Directions: How many hundreds, tens and ones?

465	=>	4	6	5
384	=>	3	8	4
987	=>	9	8	7
108	=>	1	0	8
504	=>	5	0	4
875	=>	8	7	5
237	=>	2	3	7

HOW DID YOU DO?

© 15Worksheets.com