Name _____

DOMINO SUBTRACTION

Count the dots to subtract and write the correct answer.

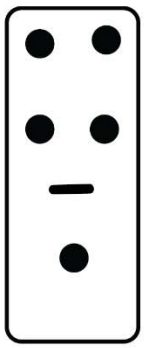

= 3

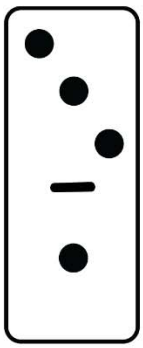

= 2

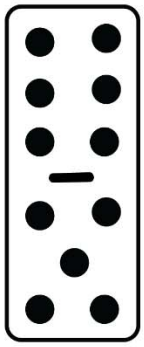

= 1

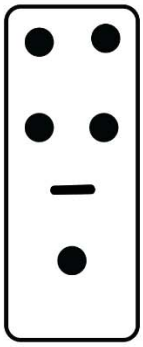

= 3

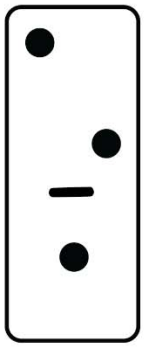

= 1

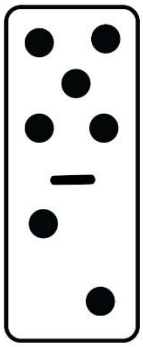

= 3

© 15Worksheets.com