Name _____

Division using Models

Complete the division sentence for each model.

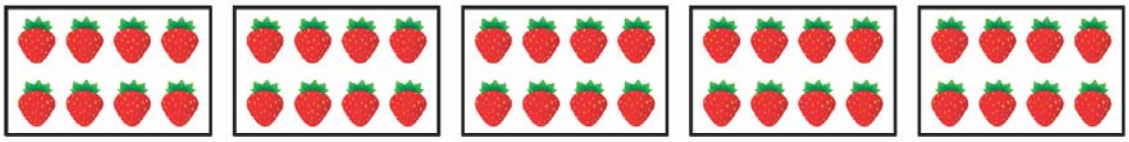

$\square \div 5 = 8$

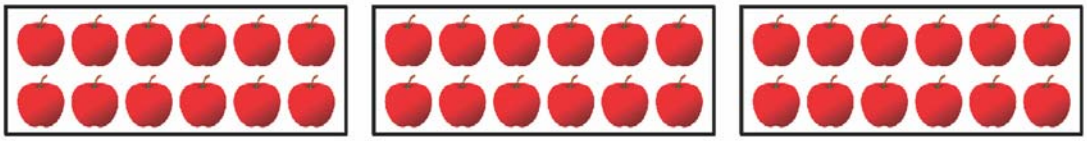

$36 \div \square = 12$

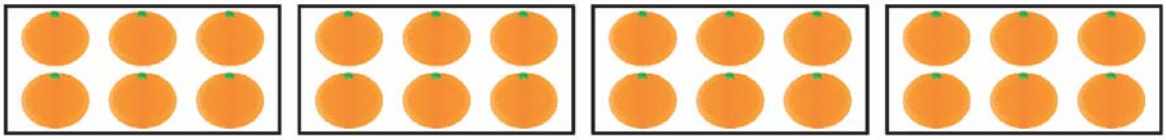

$24 \div 4 = \square$

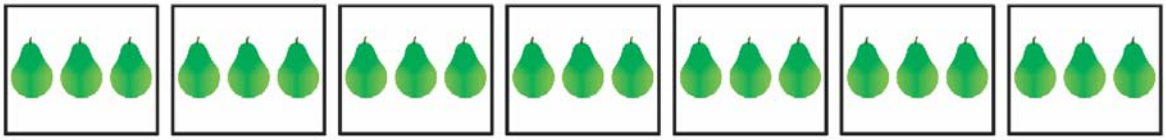

$\square \div 7 = 3$

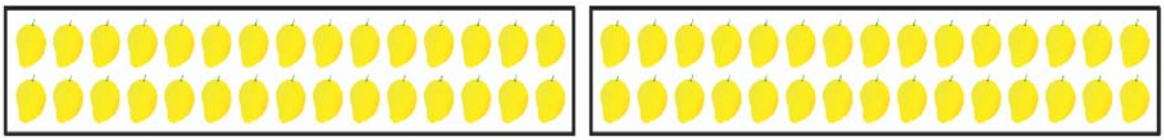

$\square \div 2 = 30$

© 15Worksheets.com