Name _____

Adding Three Numbers

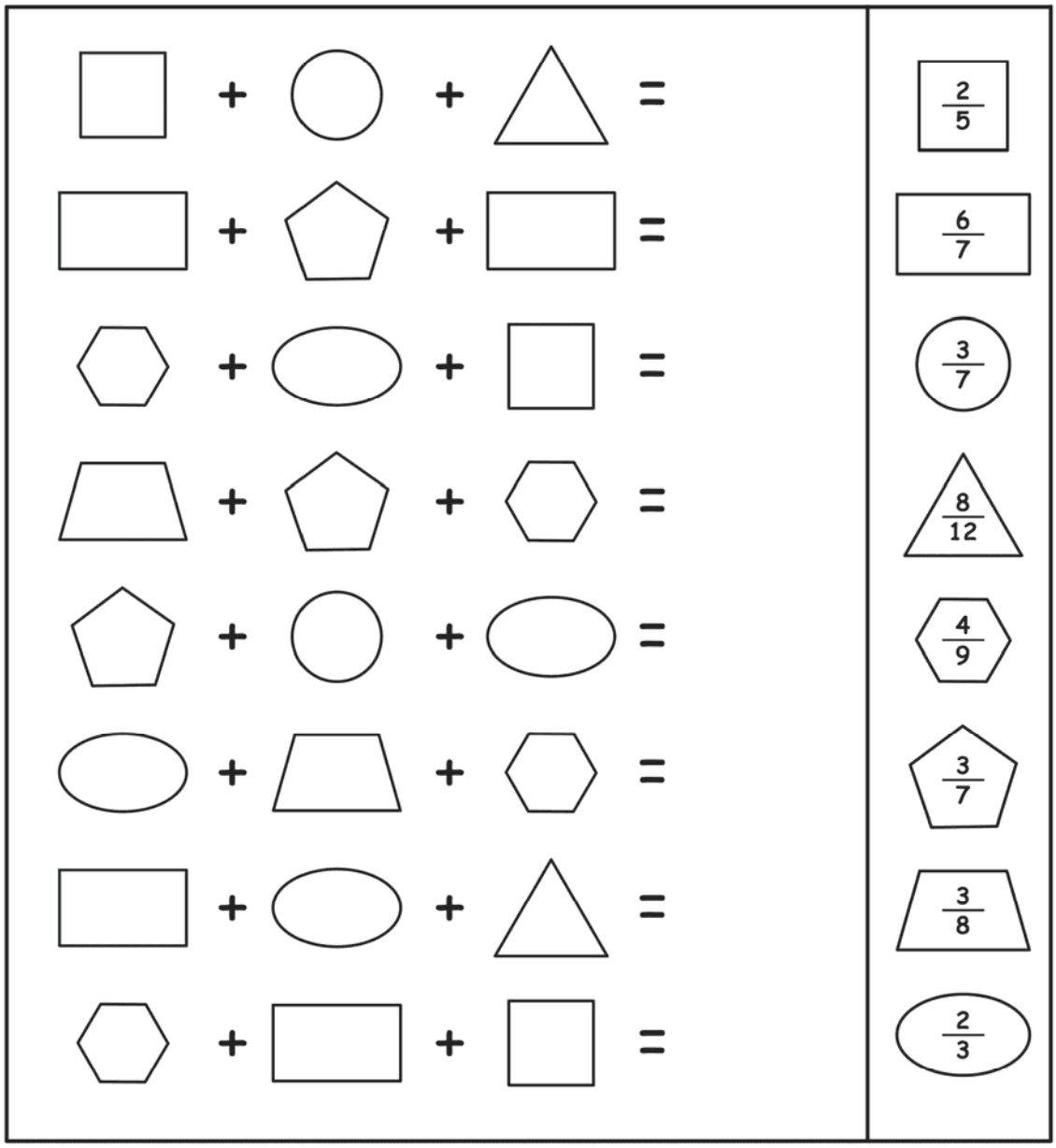

Write the correct number in the shape and add them.

© 15Worksheets.com