ANSWERS

Group A	Group B	Does Group A have more or less dots?
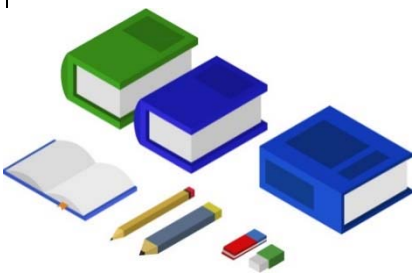	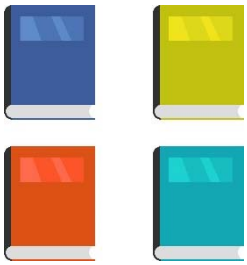	More
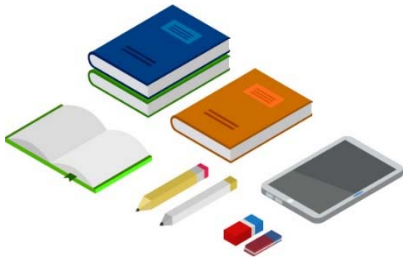	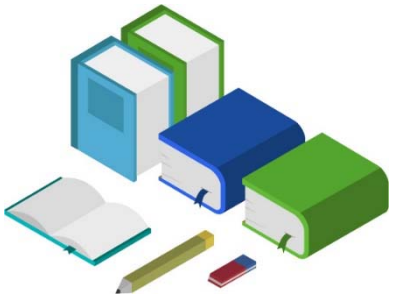	More
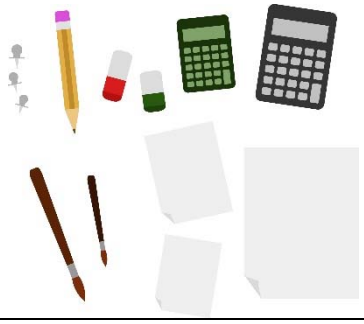	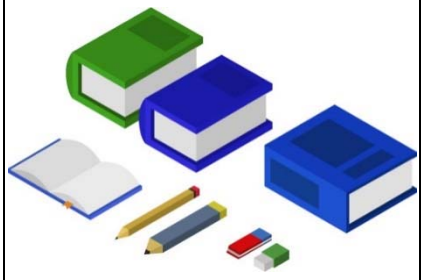	More
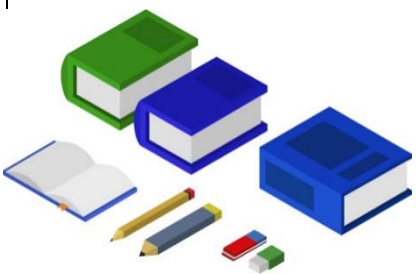	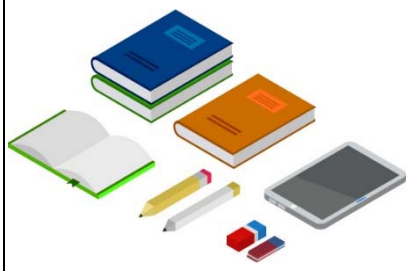	Less

© 15Worksheets.com