NAME: _____

COUNTING IN GROUPS

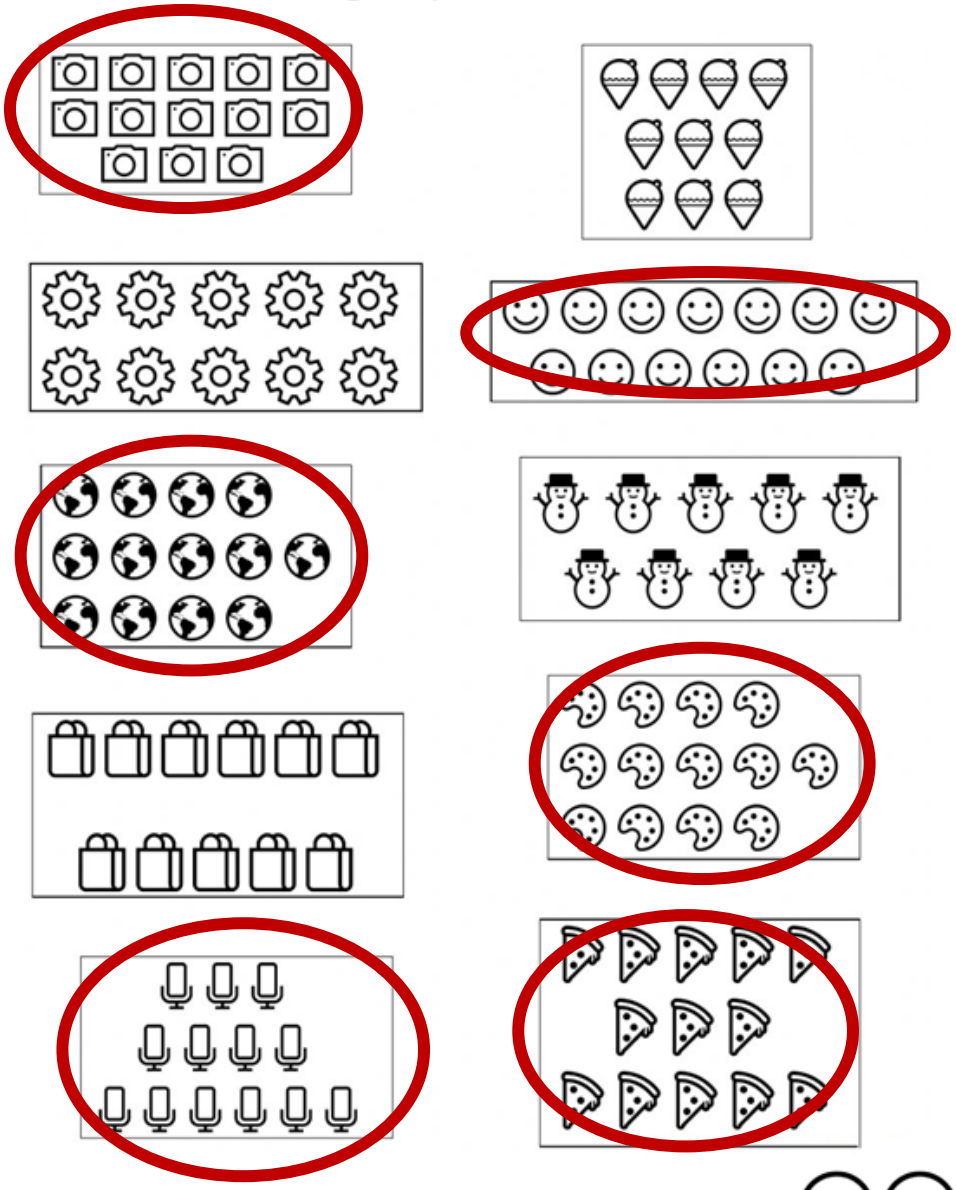

Count to find the groups that have 13.

HOW DID YOU DO?

© 15Worksheets.com