NAME: _____

MEASURE WITH A SCALE

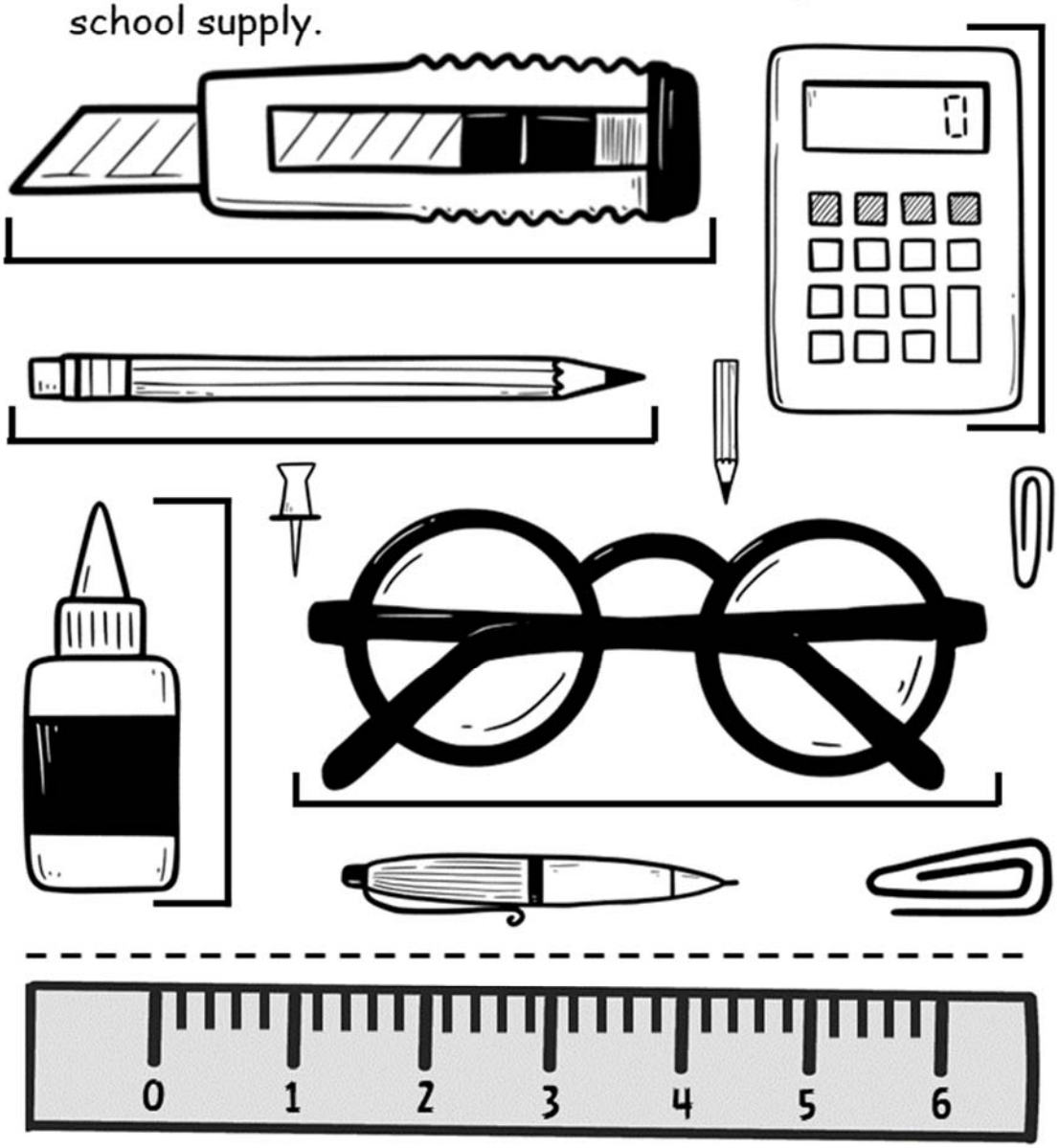

Cut out the ruler and measure the length of each school supply.

HOW DID YOU DO?

© 15Worksheets.com