NAME: _____

COUNTING IN GROUPS

Count the number of blocks in each set.

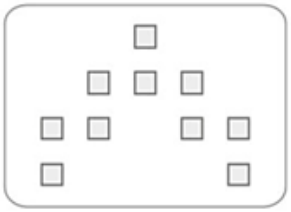

10

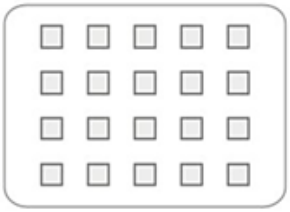

20

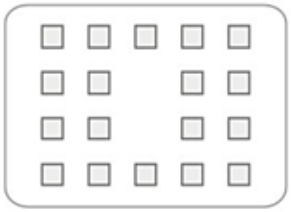

18

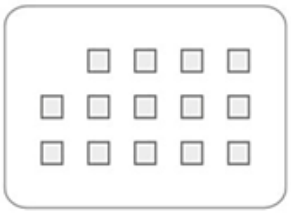

14

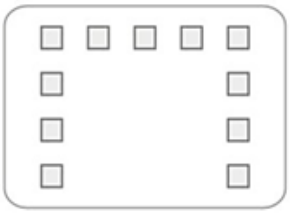

11

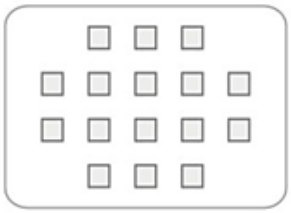

16

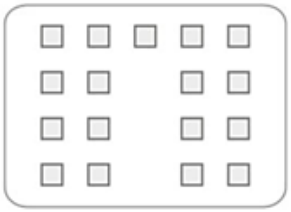

17

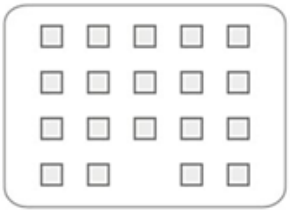

19

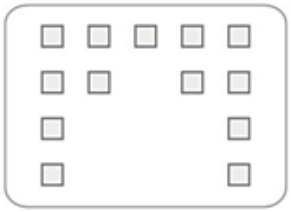

13

HOW DID YOU DO?

© 15Worksheets.com