Name _____

Addition

4 + 3 = 7	
2 + 4 =	
3 + 3 =	
5 + 2 =	
6 + 2 =	
5 + 5 =	
3 + 6 =	

© 15Worksheets.com