Name _____

Addition

Count and add the objects

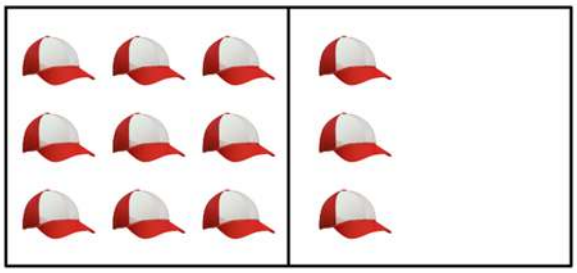

9 + 3 = ☐

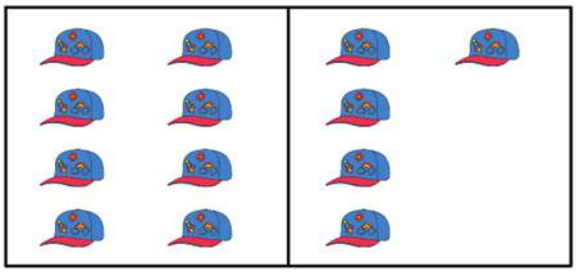

8 + 5 = ☐

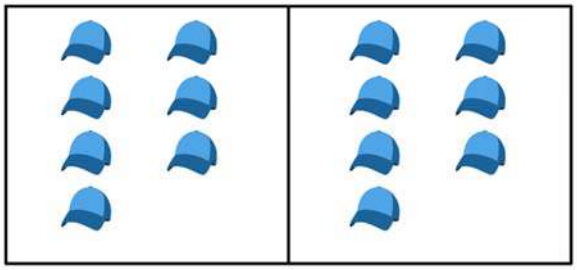

7 + 7 = ☐

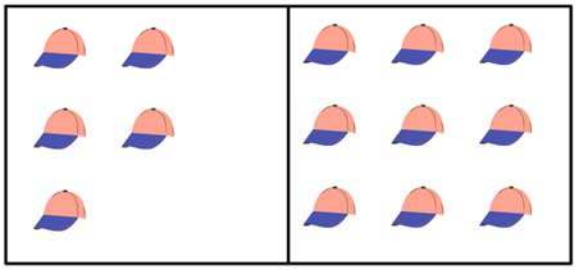

5 + 9 = ☐

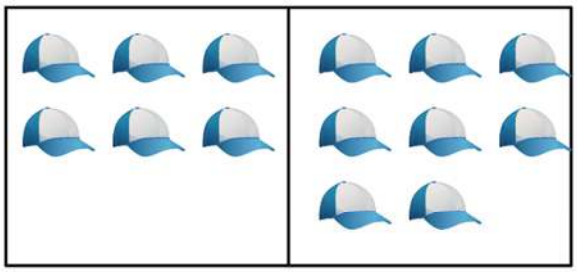

6 + 8 = ☐

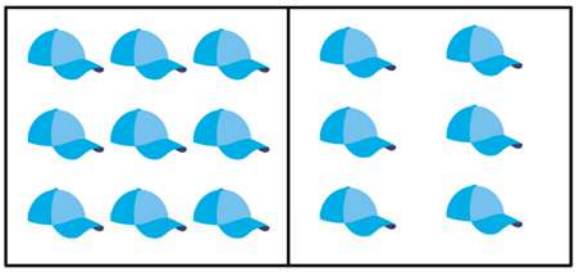

9 + 6 = ☐

© 15Worksheets.com