Name _____

# Addition

**Add and Tick the correct answer**

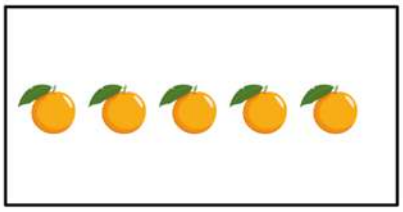
+
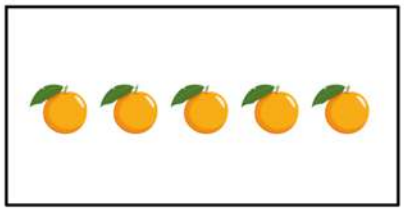
= 10 ☐ 12 ☐ 15 ☐

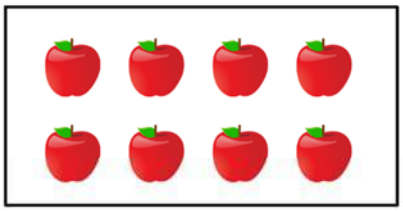
+
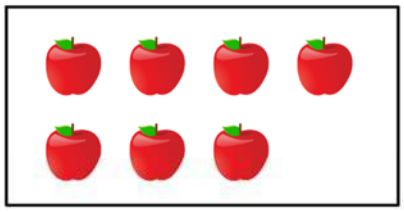
= 18 ☐ 15 ☐ 10 ☐

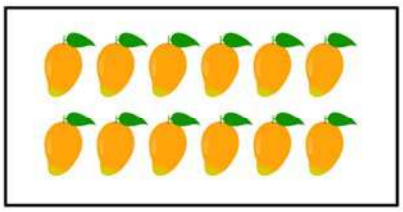
+
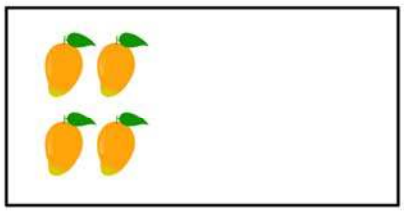
= 16 ☐ 17 ☐ 13 ☐

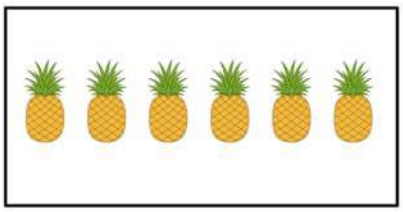
+
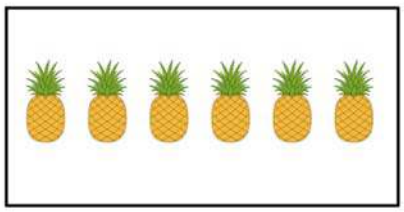
= 14 ☐ 12 ☐ 15 ☐

© 15Worksheets.com