NAME: _____

SUBTRACTION WITHIN 5

Solve subtraction problems.

1. 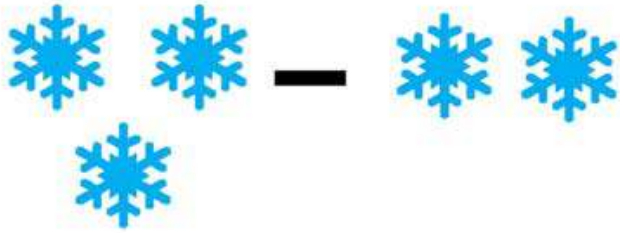 = 1

2. 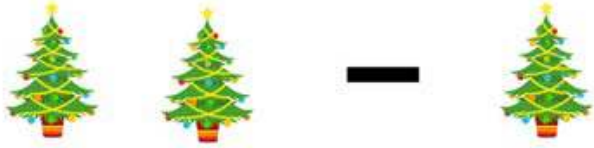 = 1

3. 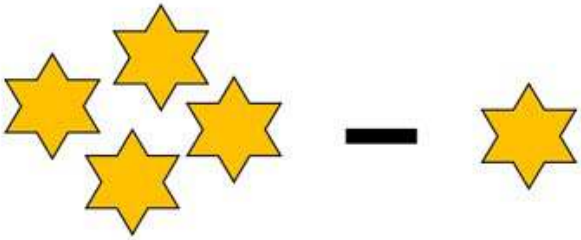 = 3

4. 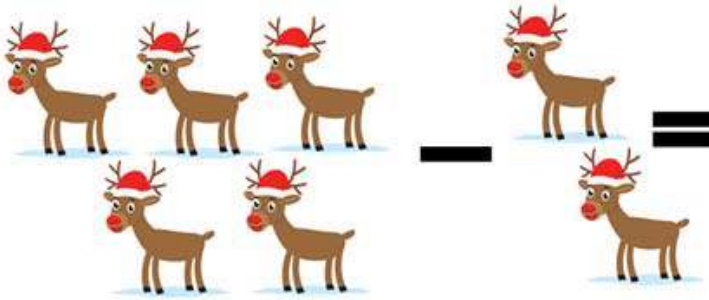 = 3

HOW DID YOU DO? ☺ 😐 ☹

© 15Worksheets.com