Name _____

Subtract by crossing out

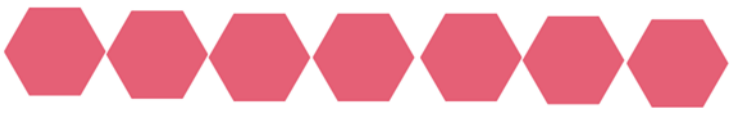

Use the shapes to display this problem and then tell how many are left on the line.

7 - 3 _____

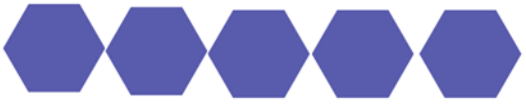

5 - 4 _____

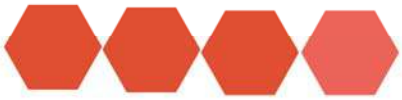

4 - 1 _____

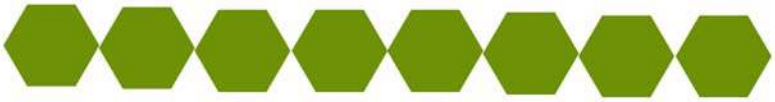

8 - 2 _____

© 15Worksheets.com