NAME: _____

APPLE SUBTRACTION

Solve the subtraction by crossing out the numbers to be subtracted. Write the answers on the line.

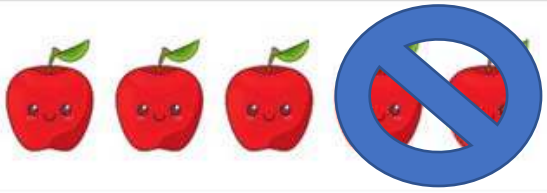

- 2 = 3 _____

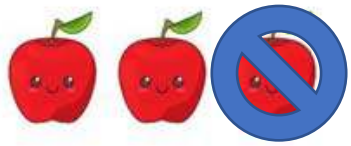

- 1 = 2 _____

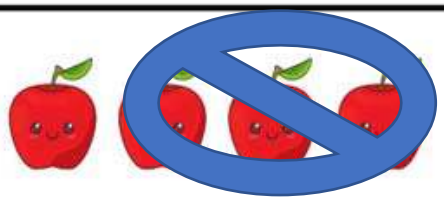

- 3 = 1 _____

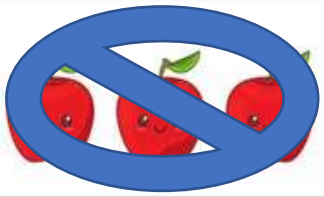

- 3 = 0 _____

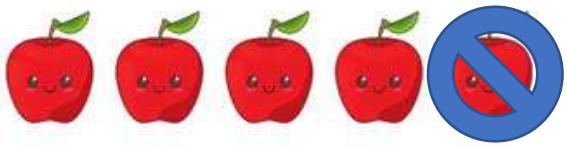

- 1 = 4 _____

HOW DID YOU DO? ☺ 😐 ☹

© 15Worksheets.com