NAME: _____

USING A RULER TO MEASURE HEIGHT

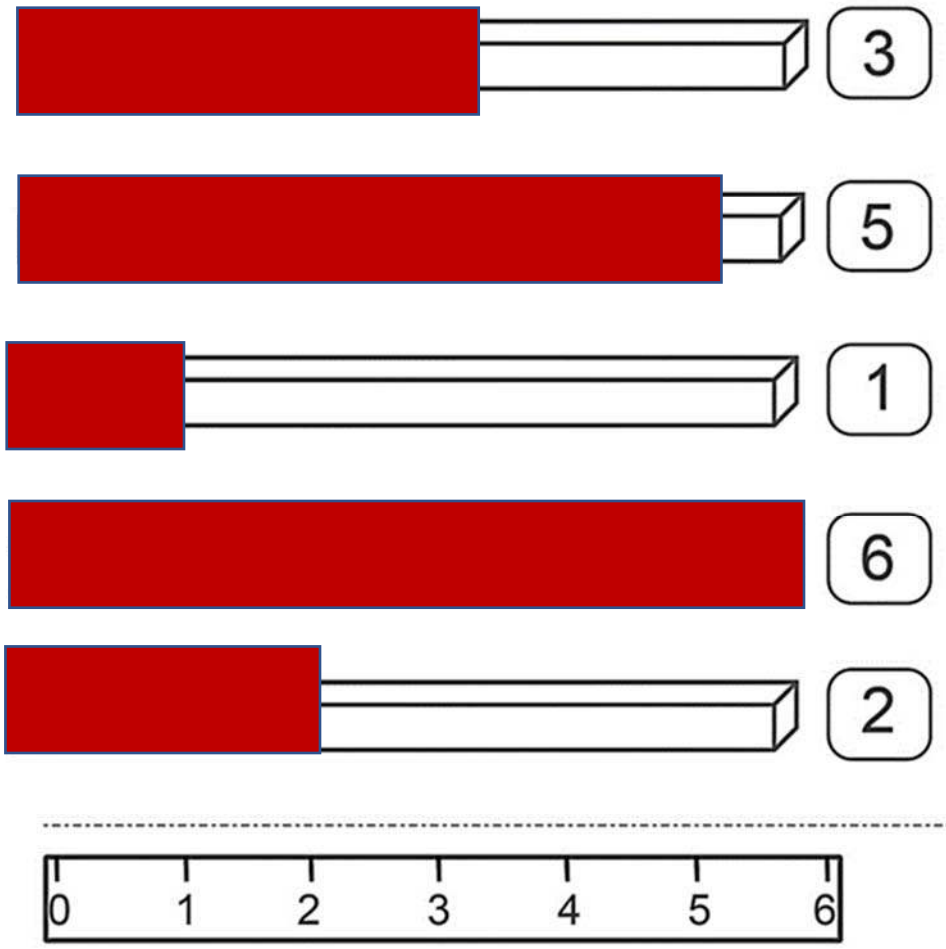

Measure the bar and color the length shown.

QUALIFICATION:

Answer Key