Name _____

NAME: _____

SKIP COUNT BY 10s

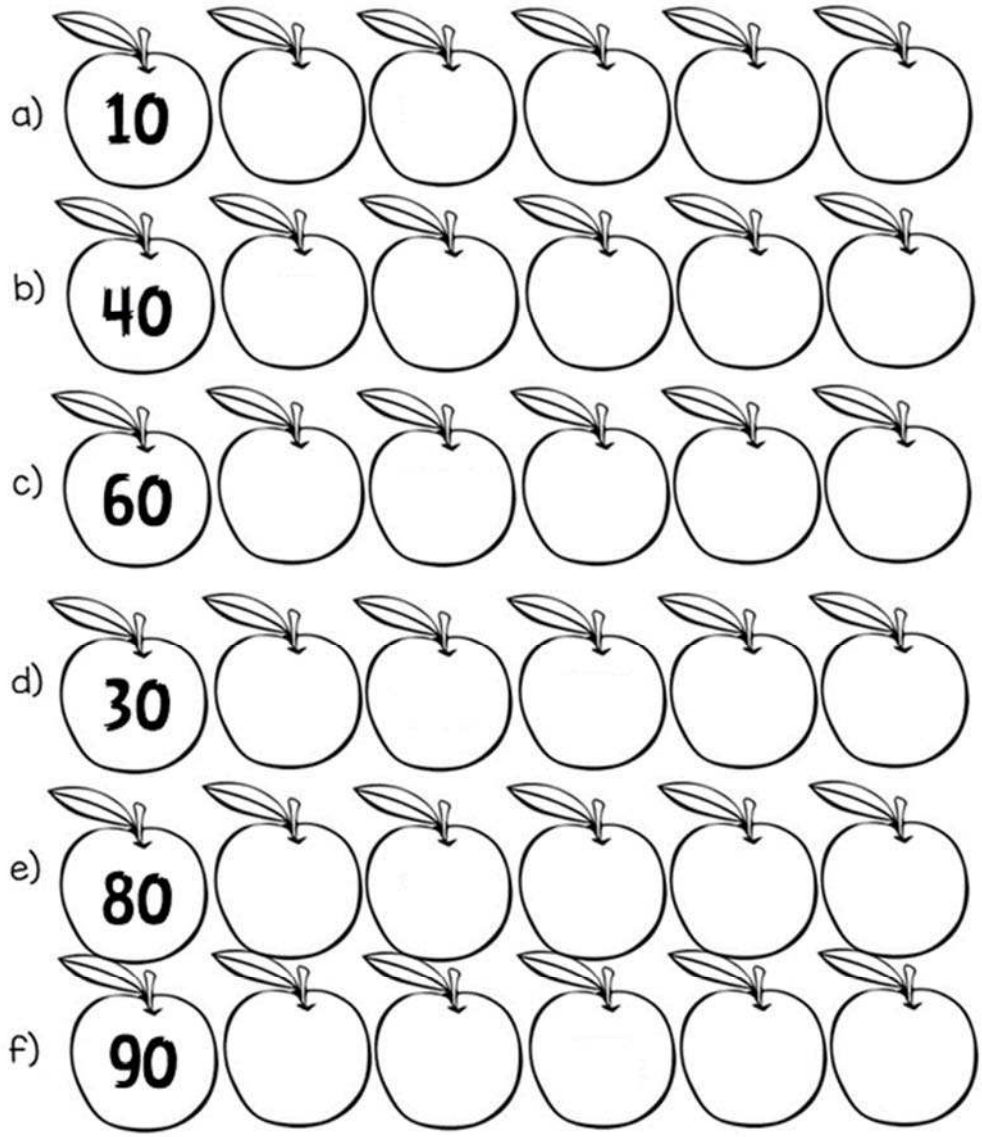

Count by 10s and fill in the missing numbers in each group.

HOW DID YOU DO?

© 15Worksheets.com