Name _____

One more & One less

Count the number of shapes. Draw one shape less on the left and one shape more on the right.

Draw one more		Draw one less
	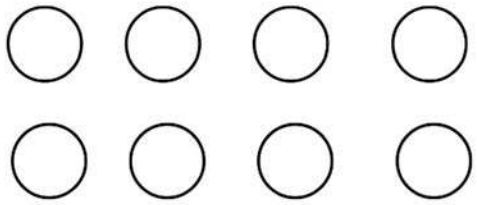	
	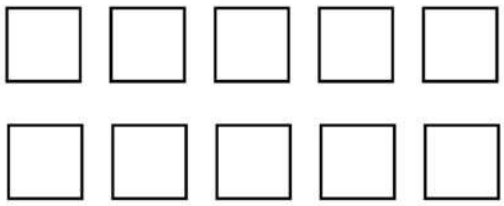	
	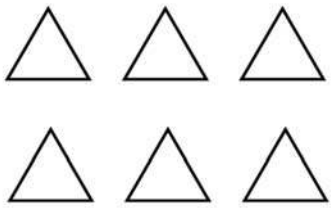	
	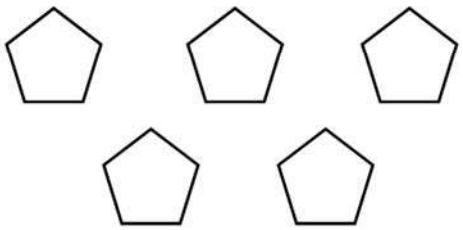	

© 15Worksheets.com