Answer Key

NAME: _____

COUNTING CORNERS AND SIDES

Shapes	How many sides?	How many corners?
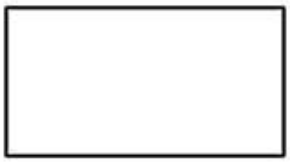	4	4
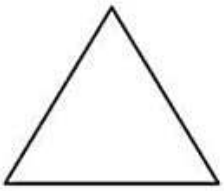	3	3
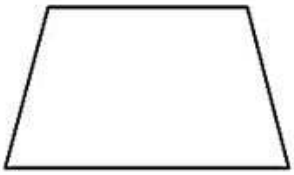	4	4
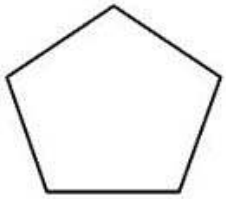	5	5
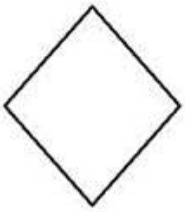	4	4

HOW DID YOU DO? ☺ 😐 ☹

© 15Worksheets.com