Name _____

Matching Coins

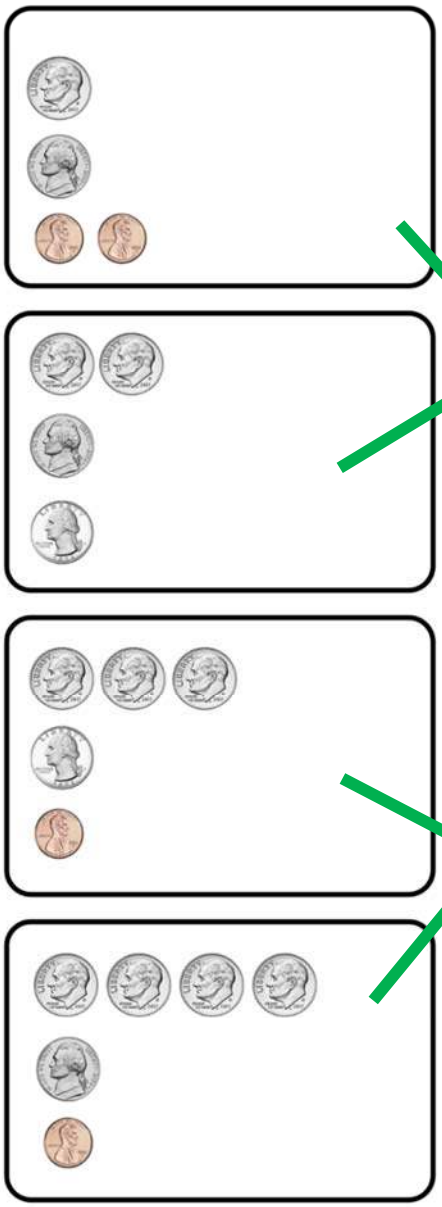

Direction: Match the values to the groups of coins.

50 ¢

46 ¢

17 ¢

56 ¢

© 15Worksheets.com