NAME: _____

MEASURING OBJECT - BLOCKS

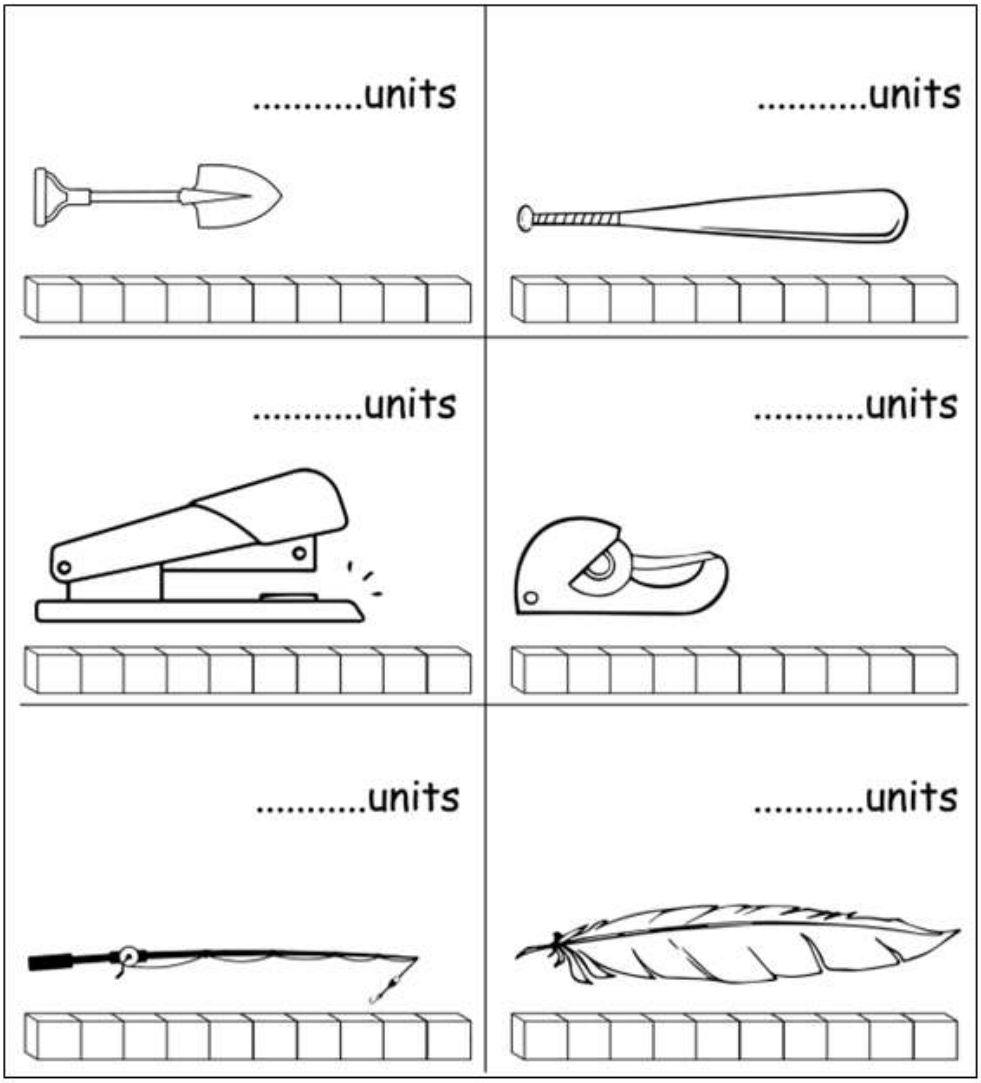

Directions: Shade in the blocks to match the length of the object. Measure and write the number of blocks for each object.

HOW DID YOU DO? ☺ 😐 ☹

© 15Worksheets.com