NAME: _____

READING A RULER

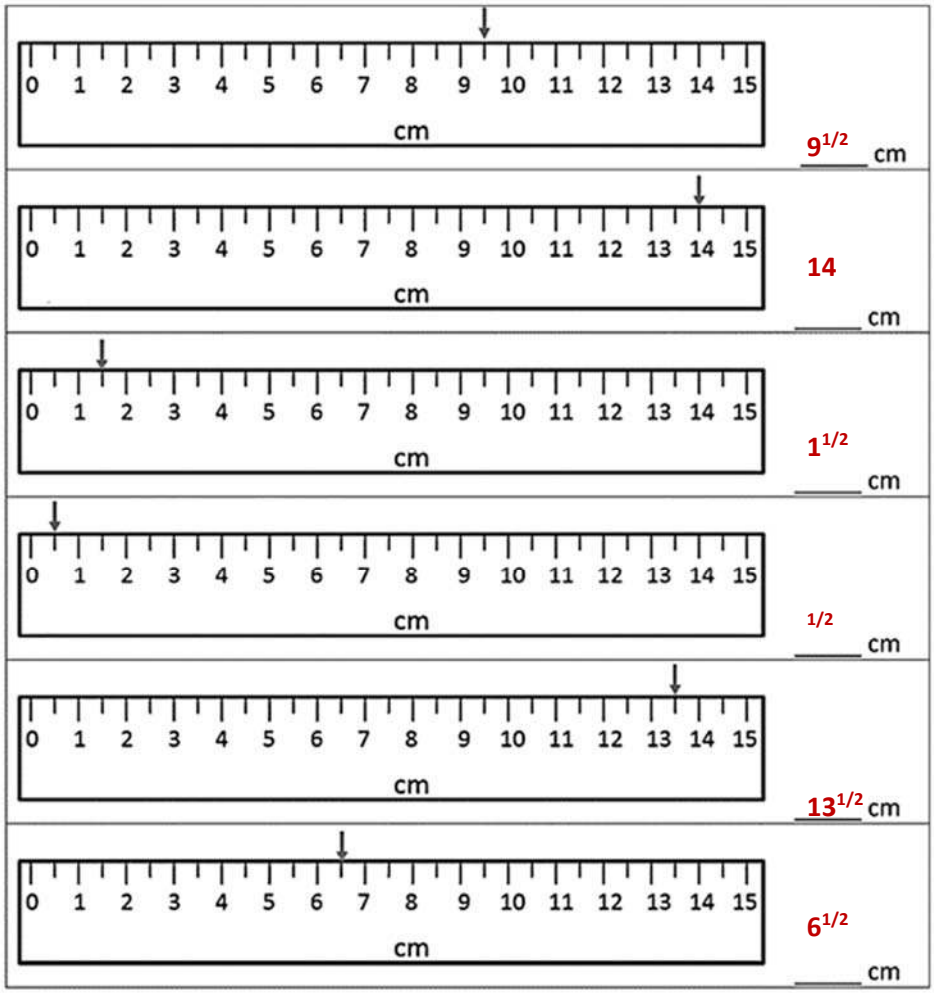

How many cm does the arrow show?

QUALIFICATION:

Answer Key

© 15Worksheets.com