Name _____

Matching Coins

Direction: Match the values to the groups of coins.

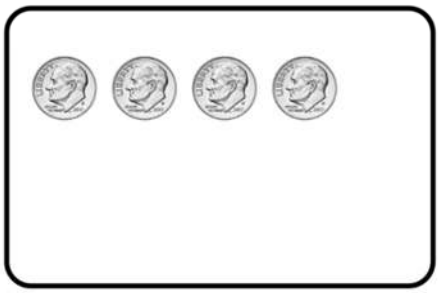

71 ¢

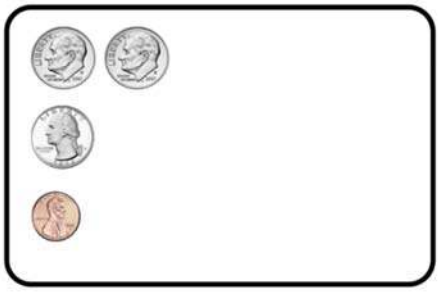

46 ¢

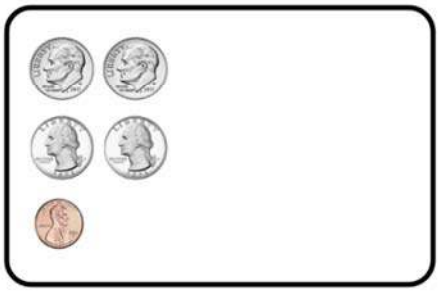

32 ¢

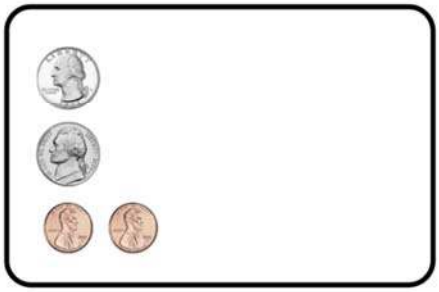

40 ¢

© 15Worksheets.com