Name _____

NAME: _____

TALLY MARKS

Count the objects. Then write the tally marks and the number.

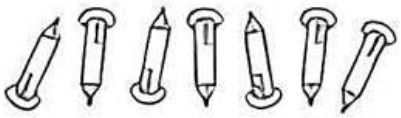	7	~~IIII~~ II
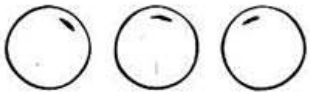	3	III
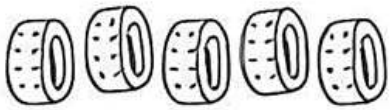	5	~~IIII~~
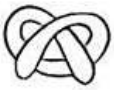	1	I
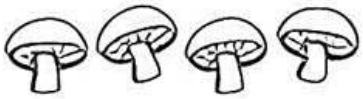	4	IIII
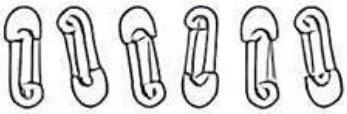	6	~~IIII~~ I

QUALIFICATION: ☺ 😐 ☹

Answer Key