NAME: _____

BASE TEN BLOCKS WORKSHEETS

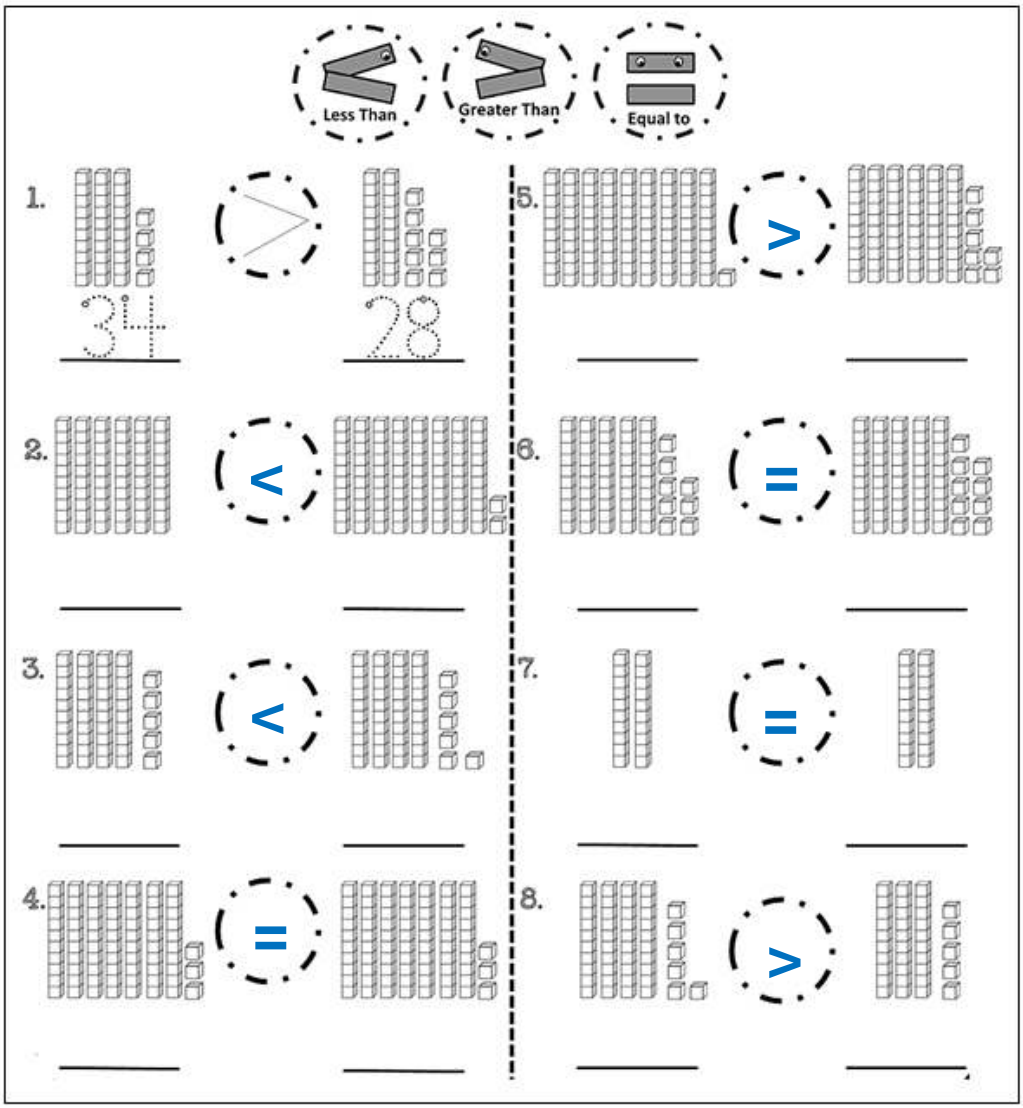

Write each number below the base ten blocks.

Then write a symbol to compare the numbers.

HOW DID YOU DO?

© 15Worksheets.com