Name _____

JOHN'S BAKERY

How many Food elements do you count?
Cut the objects and write the number in the box next to it.

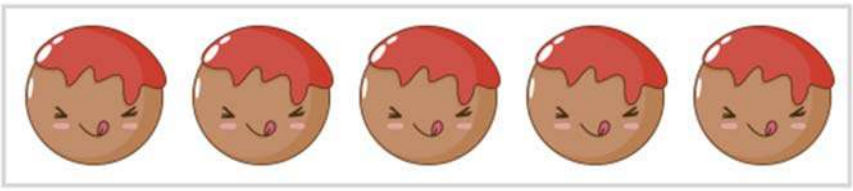

5

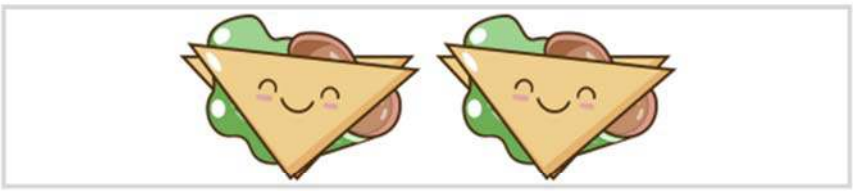

2

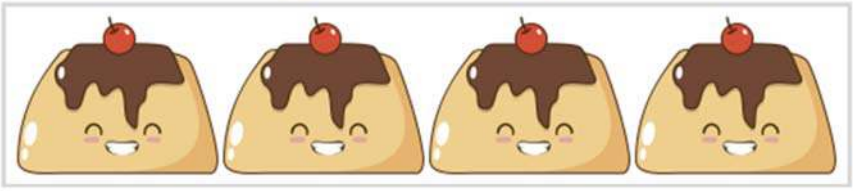

4

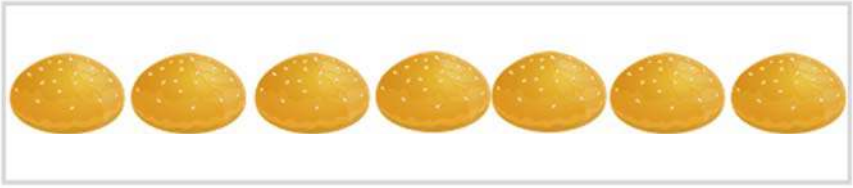

7

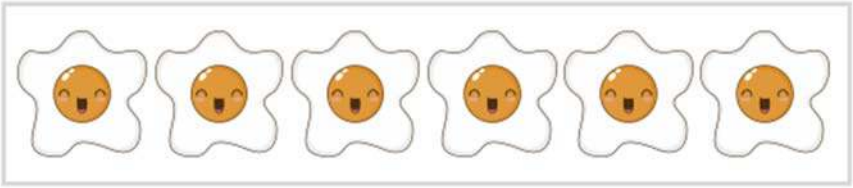

6

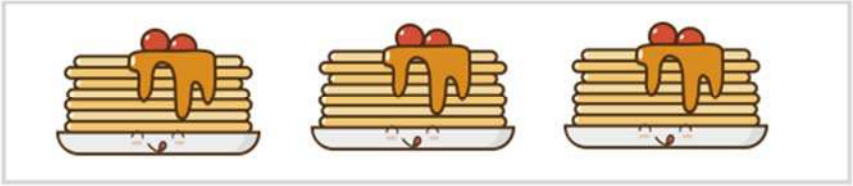

3

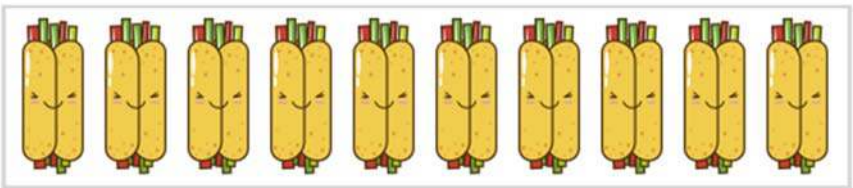

10

© 15Worksheets.com