Answer Key

NAME: _____

HOW MANY SIDES?

Count the sides of each shape and circle the correct number.

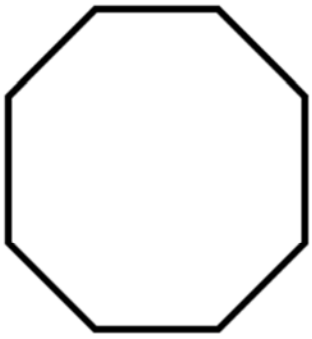

octagon

6	8	4

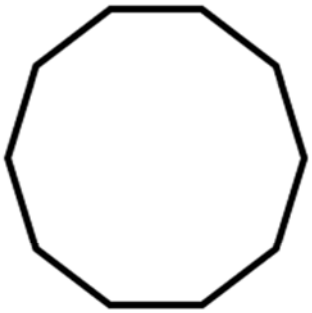

decagon

9	5	10

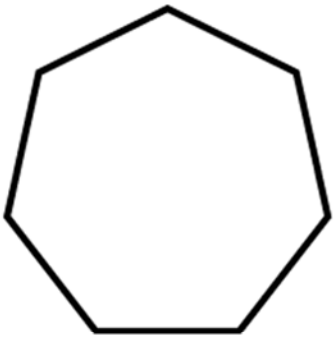

heptagon

7	8	6

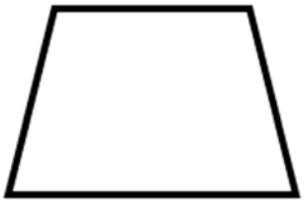

trapezoid

8	4	6

HOW DID YOU DO? ☺ 😐 ☹

© 15Worksheets.com