Name _____

NAME: _____

# SKIP COUNT BY 10s

Count by 10s and fill in the missing numbers in each group.

a) 10 20 30 40 50

b) 30 40 50 60 70

c) 70 80 90 100 110

d) 90 100 110 120 130

e) 20 30 40 50 60

f) 50 60 70 80 90

HOW DID YOU DO?

© 15Worksheets.com