Name _____

CANDY SUBTRACTION

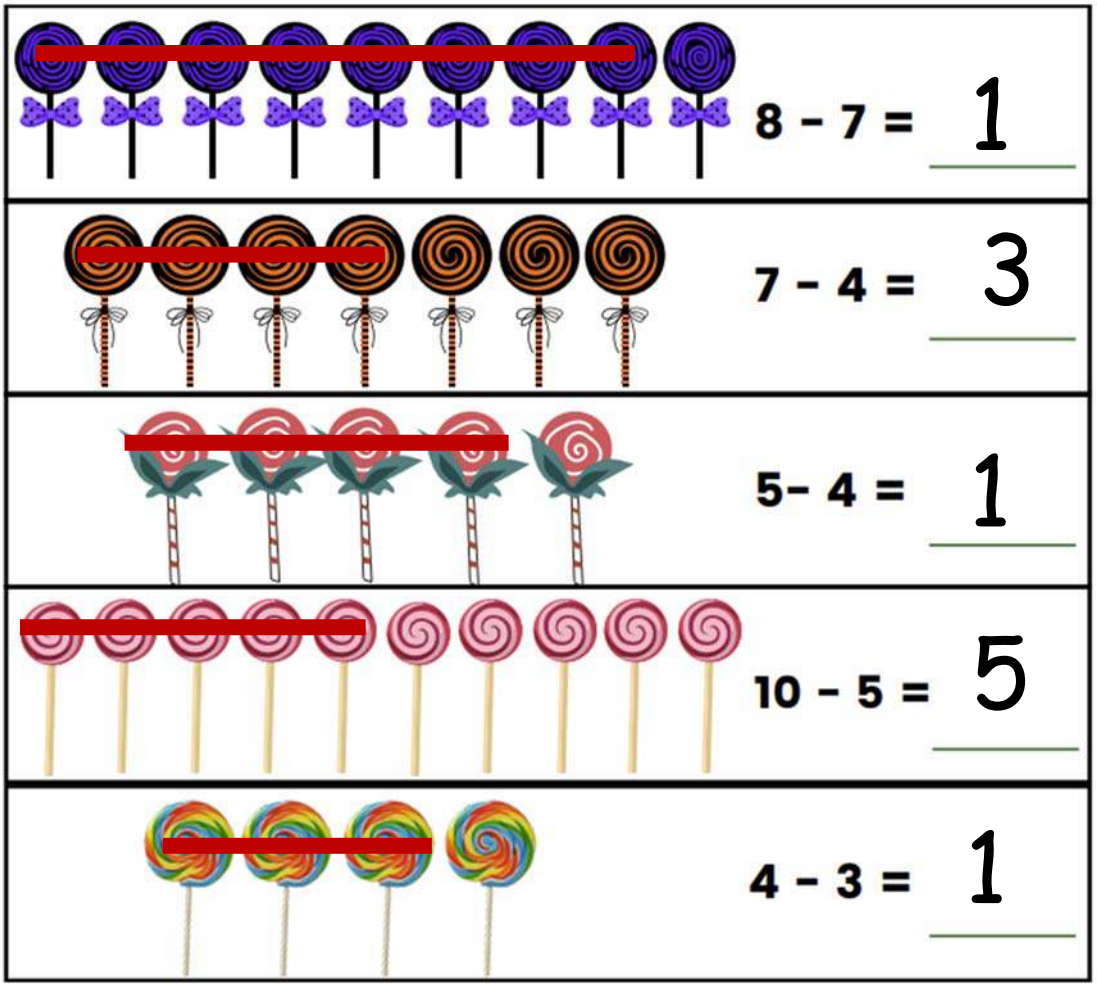

Solve the subtraction by crossing out the numbers to be subtracted. Write the answers in the blank.

© 15Worksheets.com