NAME: _____

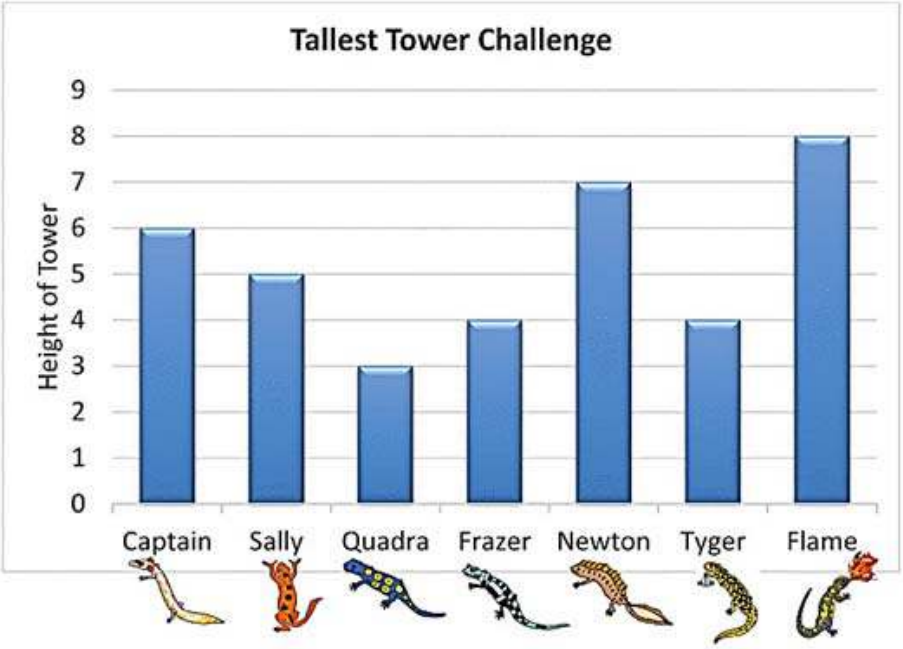

Here is a bar graph showing how tall their towers were.

1) How high was Sally's tower? _____

2) How high was Frazer's tower? _____

3) How high was Newton's tower? _____

4) How high was Captain's tower? _____

5) Whose tower was the tallest? _____

6) Whose tower was the shortest? _____

QUALIFICATION: ☺ 😐 ☹

© 15Worksheets.com