NAME: _____

SKIP COUNT BY 3s

Skip count by 3s. Fill in the missing numbers

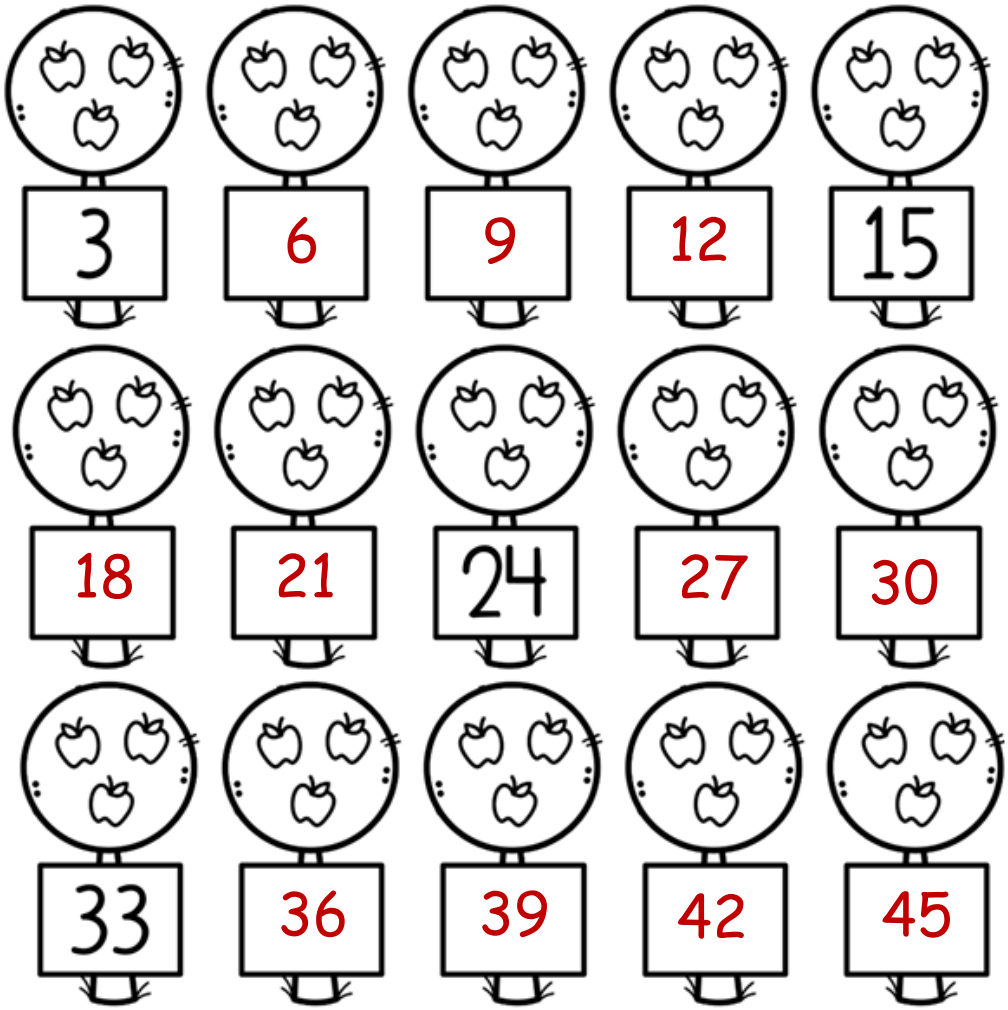

How many apples in all? _____

HOW DID YOU DO?

© 15Worksheets.com