Name _____

Matching Coins

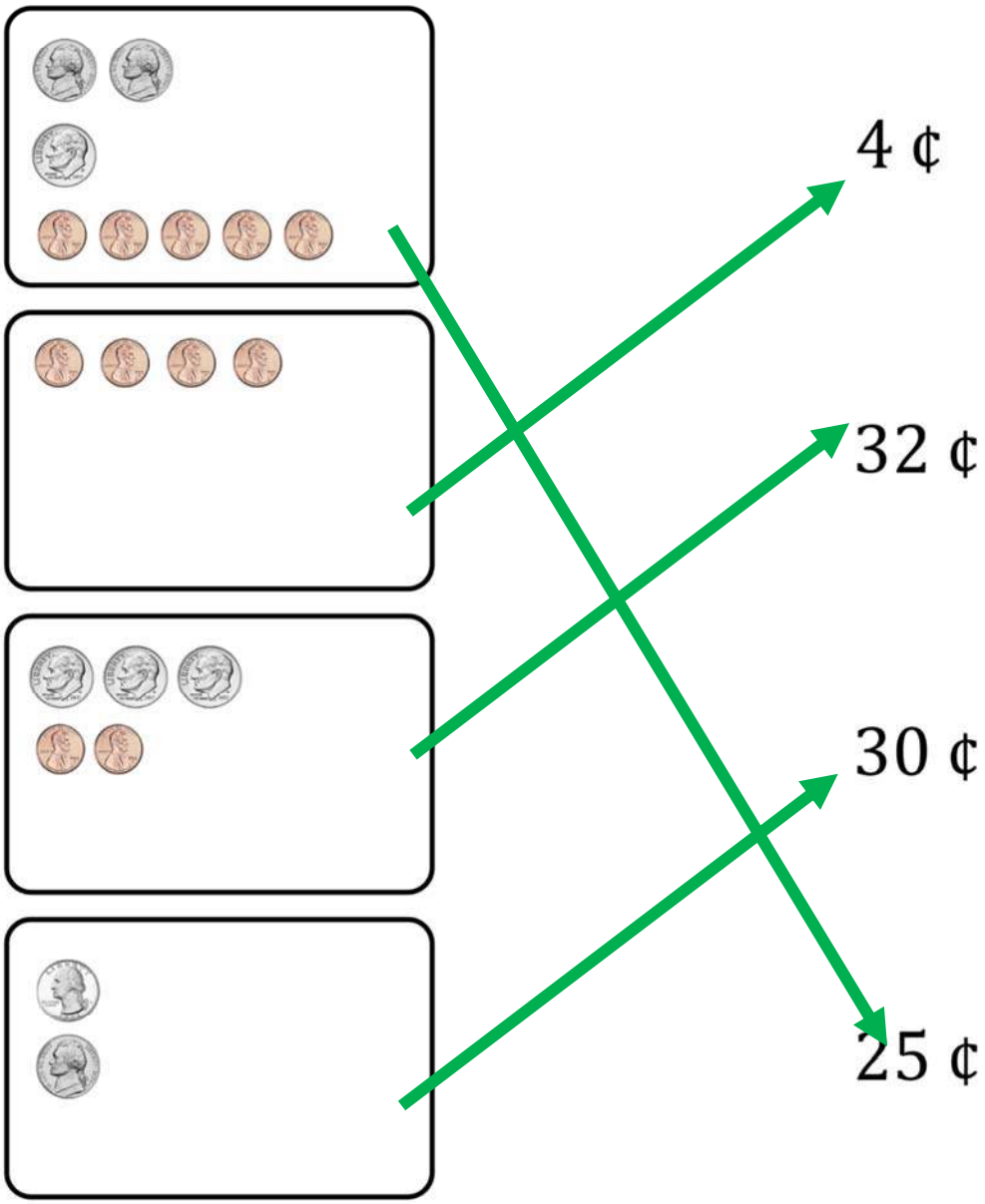

Direction: Match the values to the groups of coins.

© 15Worksheets.com